Name _____ **Date** _____

Worksheet 5.3A

Does the Sun appear to move?

During the day the Sun appears to move.

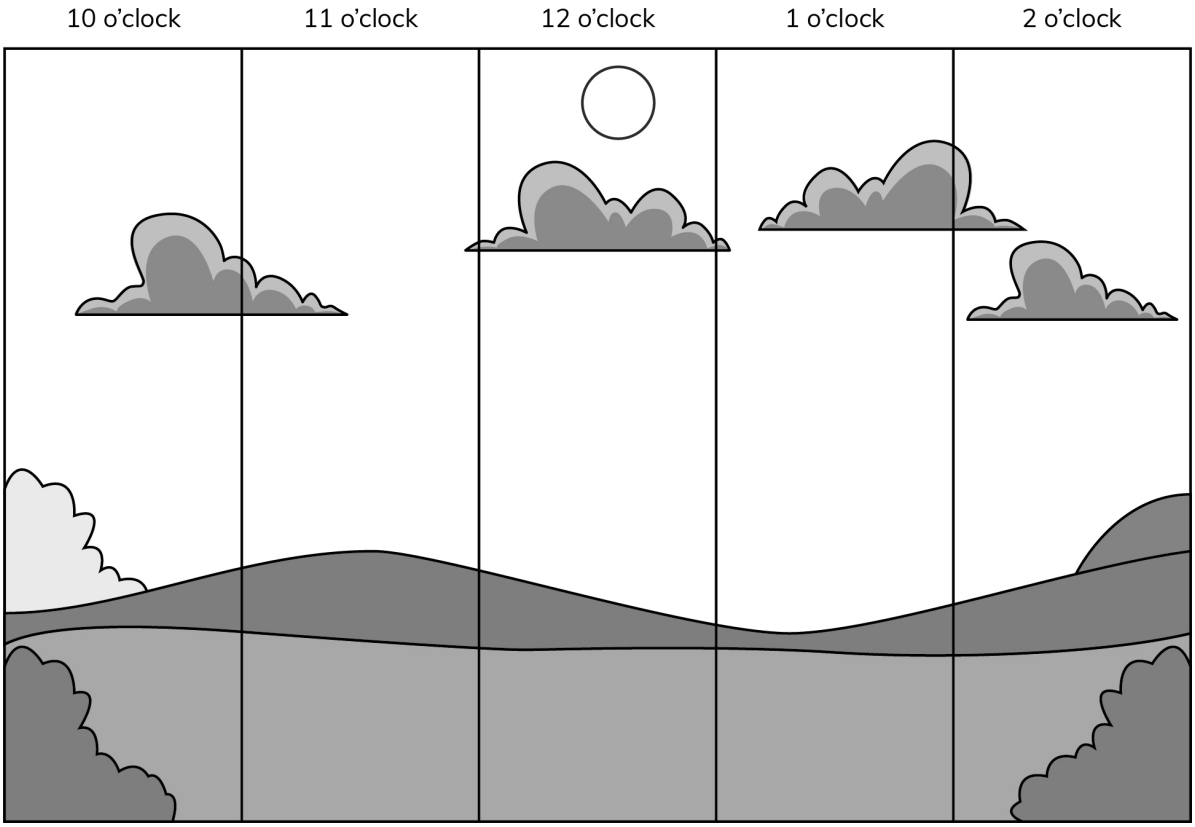

Draw in the Sun at 10 o'clock, 11 o'clock, 1 o'clock and 2 o'clock.

Name _____ **Date** _____

Worksheet 5.3B

Does the Sun appear to move?

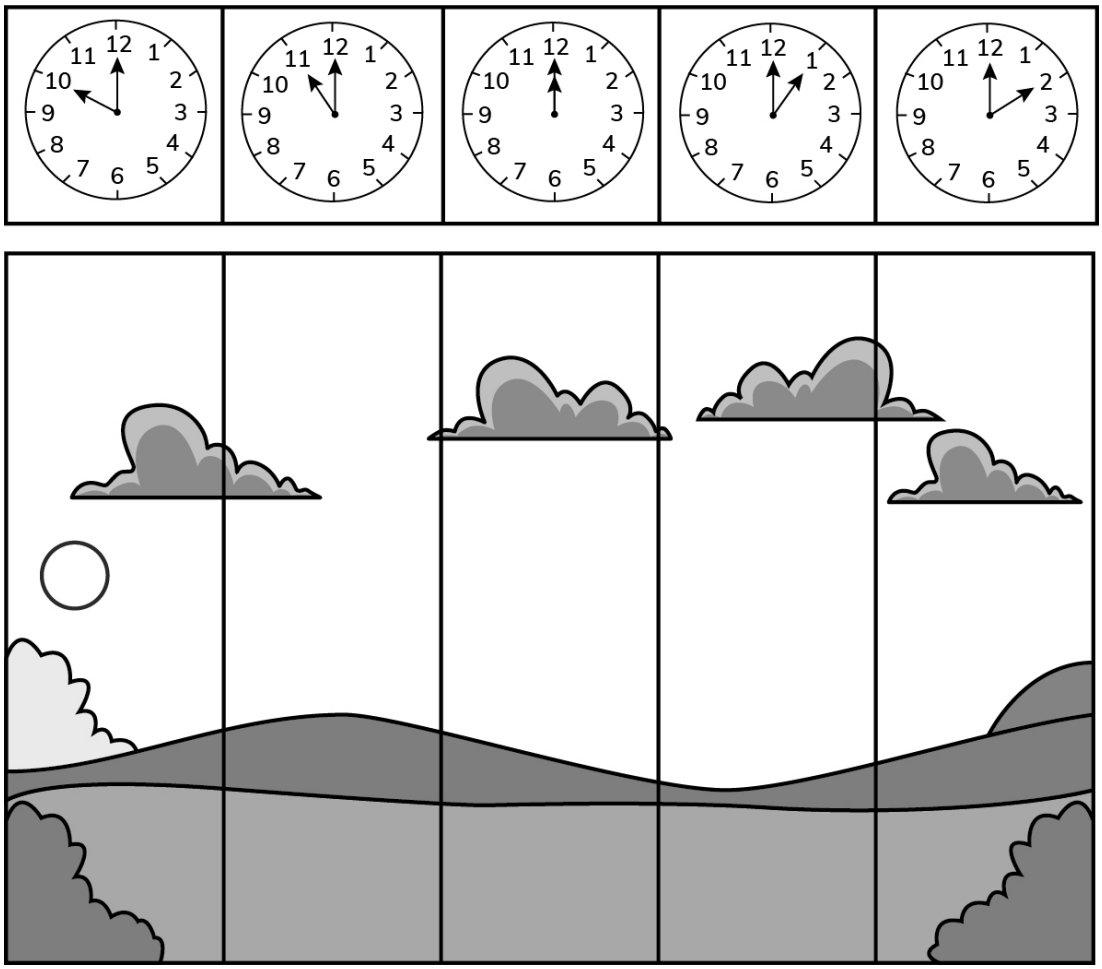

1 Draw the Sun in the sky at each time shown.

2 Finish this sentence.

During the day the Sun appears to _____.

Name _____ **Date** _____

Worksheet 5.3C

Does the Sun appear to move?

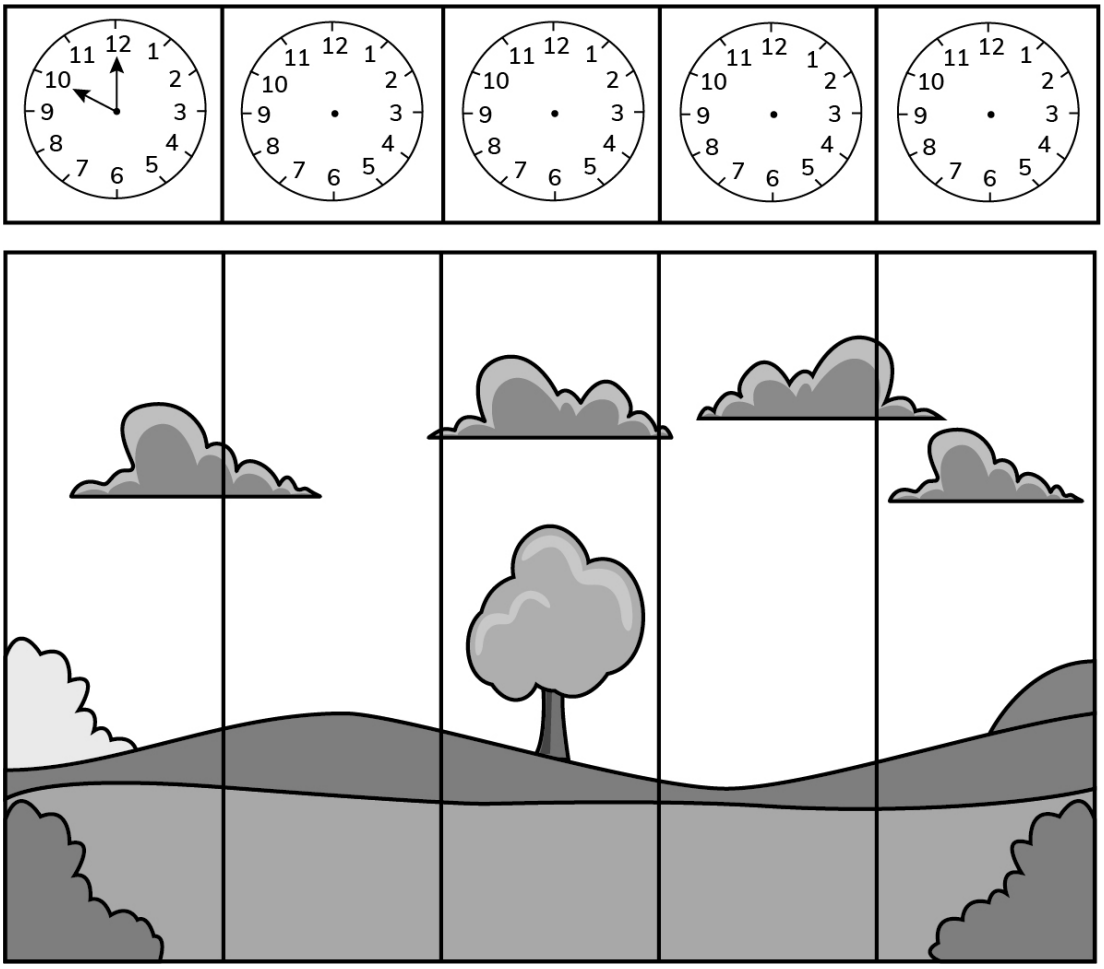

1 Add the times 11 o'clock, 12 o'clock, 1 o'clock and 2 o'clock to the clock faces.

2 Draw the Sun's position in the sky at each of the times shown on the clock faces.

3 As the Sun appears to move across the sky, it makes a pattern. The pattern is:

_____.