Max Marks: 20 Date:
Term II 2023-24

Name: _____

Formal Formative Test Unit 6 Electricity

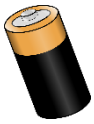

1.

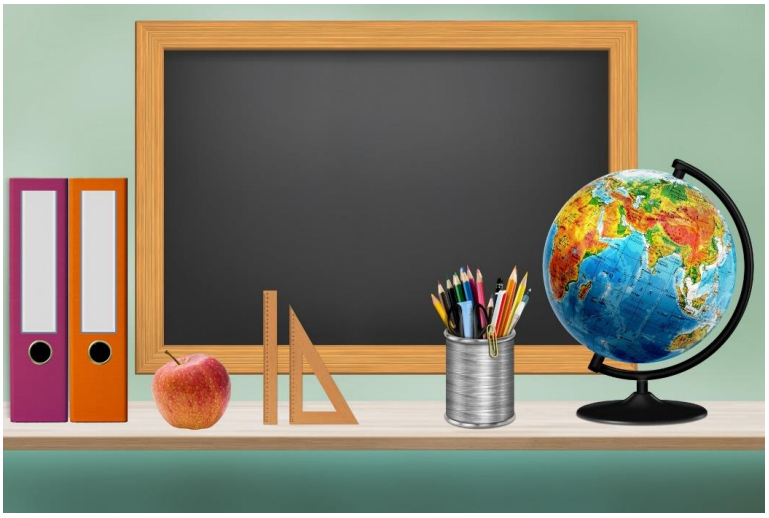

Look around your classroom.

Can you draw 2 objects that use **cells** in the classroom. / 6 marks

This item is a _____ It produces: _____	This item is a _____ It produces: _____

Max Marks: 20 Date:
Term II 2023-24

Name: _____

2.

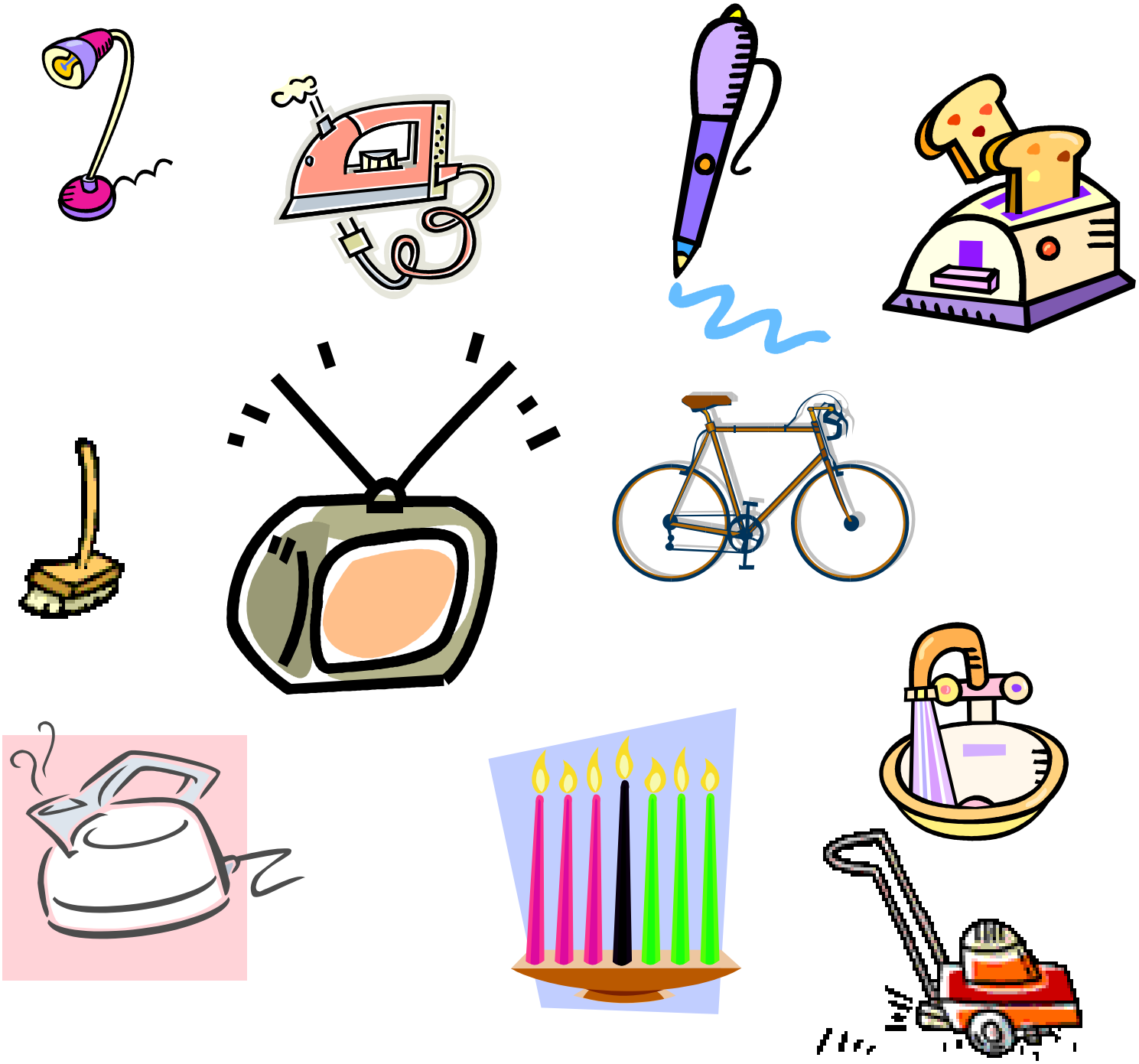

Circle the objects that use electricity? (6 marks)

Max Marks: 20 Date:
Term II 2023-24

Name: _____

3.

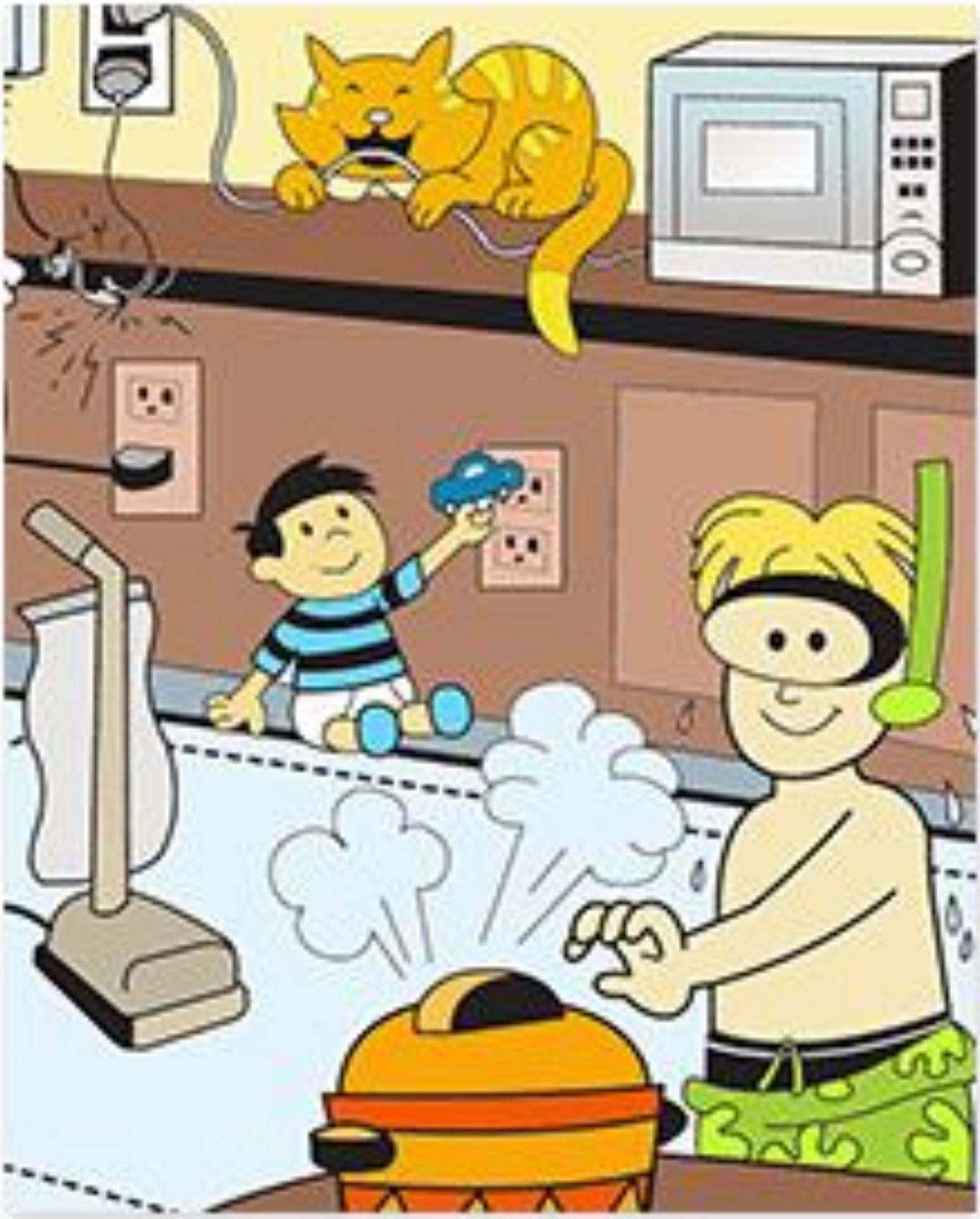

Can you spot the dangers in the picture. Cross any unsafe behavior you see in the picture. / 4 marks

Max Marks: 20 Date:
Term II 2023-24

Name: _____

4.

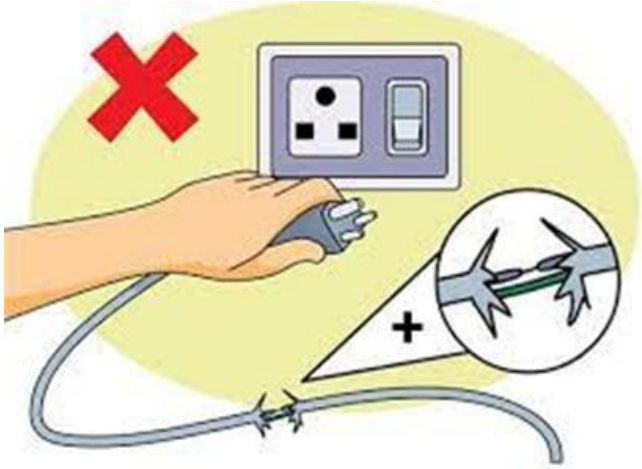

Why do you think is this picture unsafe ? / 3 marks

_____

_____

5. Make an electric safety poster. / 1 mark