Max Marks: 10
Time Duration: 15 minutes

Name: _____

Date:_____

Pop Quiz 3

1.

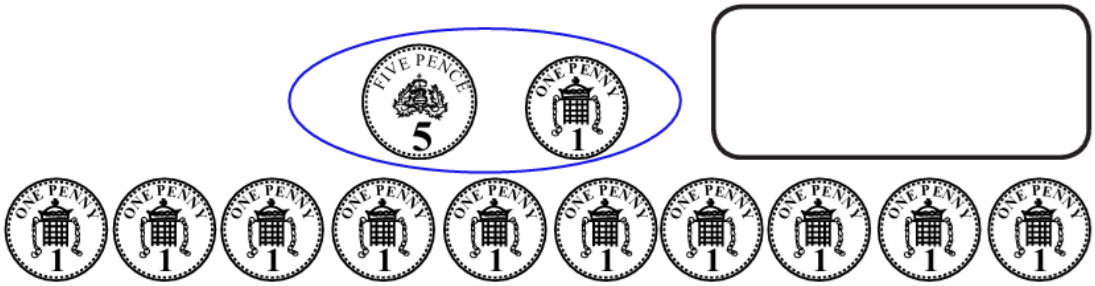

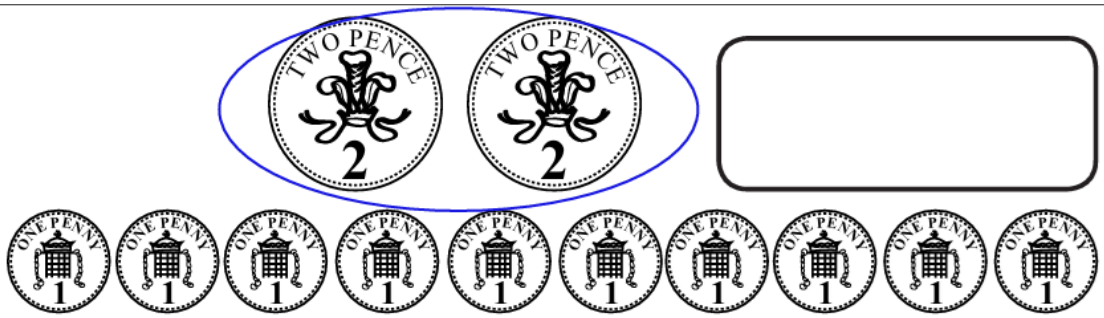

Ring the number of pennies for each group of coins. Write the total at the side. /2

2.

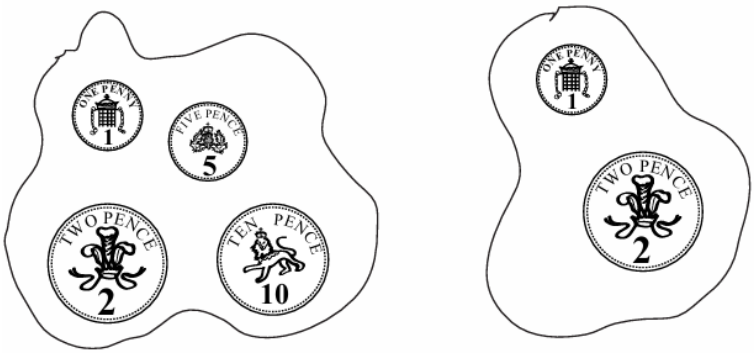

Choose one coin from each set. Add them together. Write a matching addition, e.g. 1p + 1p = 2p. /1

Max Marks: 10
Time Duration: 15 minutes

Name: _____

Date:_____

3. Find the total of the coin and draw its one coin. /2

What can you swap these coins for?	Draw one coin
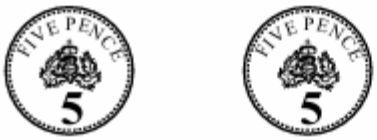	

4.

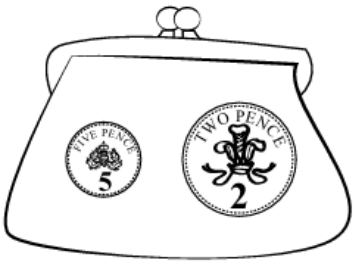

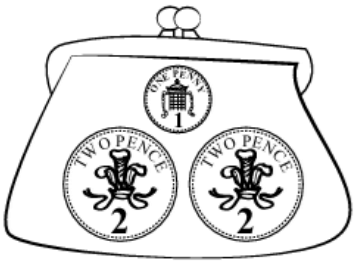

Write the total amount of the coins in the purse. /2

5. Find 2 numbers to make the number sentences correct. /2

☐ is one more than ☐ _____

☐ is two more than ☐ _____

6.

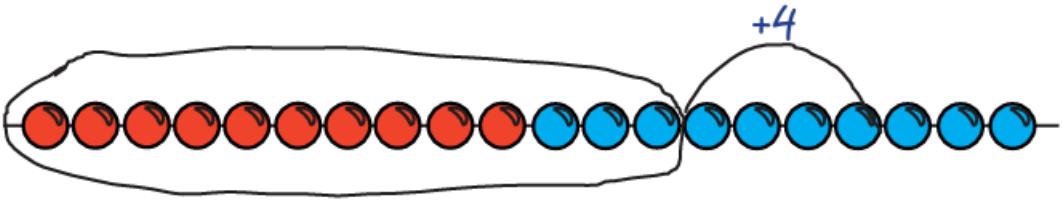

Work out the number sentence of the given beaded line. /1