Name _____ **Date** _____

Worksheet 5.1A

Light sources

Cut out these pictures and put them into two sets.

Set 1: light sources

Set 2: not light sources

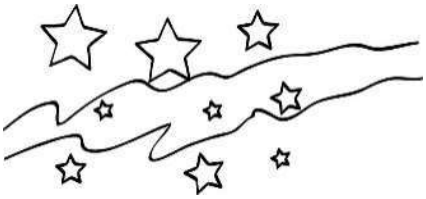 stars	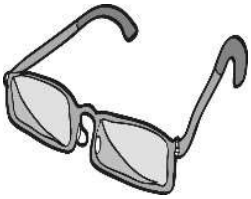 glasses	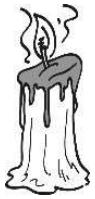 candle
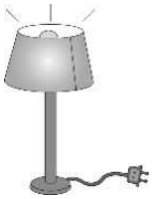 table lamp	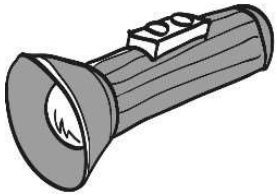 flashlight	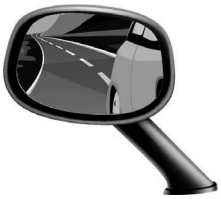 mirror
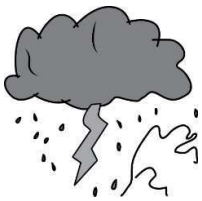 lightning	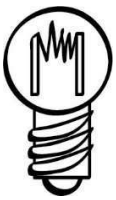 small lamp	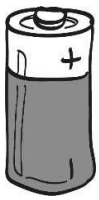 cell
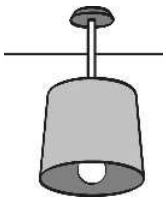 light	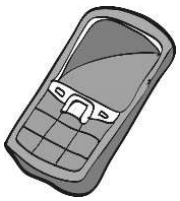 mobile phone	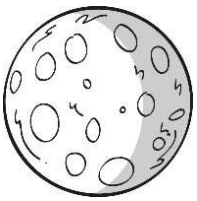 the Moon

Name _____ **Date** _____

Worksheet 5.1B

Light sources

Cut out these pictures and put them into three sets.

Set 1: not a light source

Set 2: a light source that is not bright

Set 3: a light source that is bright

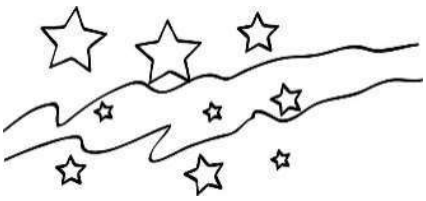 stars	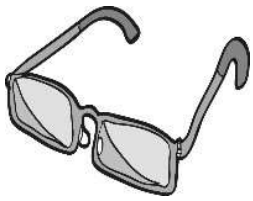 glasses	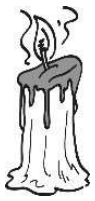 candle
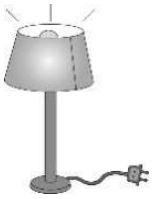 table lamp	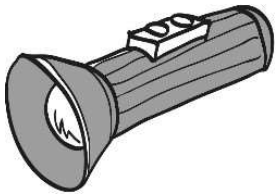 flashlight	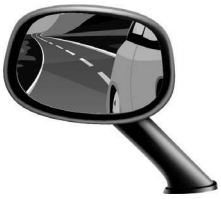 mirror
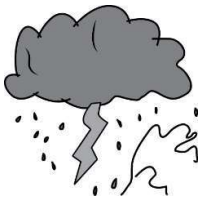 lightning	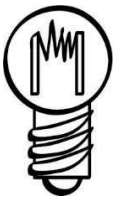 small lamp	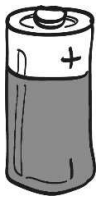 cell
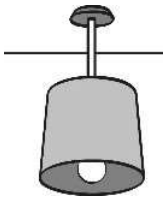 light	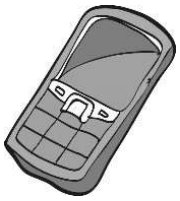 mobile phone	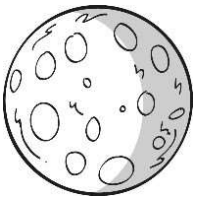 the Moon

Name _____ **Date** _____

Worksheet 5.1C

Is it a light source?

Look at each picture.

Decide whether it is a light source.

Explain your answer.

Object	Is it a light source? How do I know?
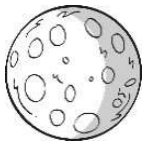 the Moon	I know the Moon is not a light source because it does not make its own light.
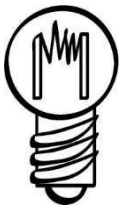 small lamp	
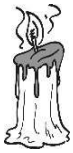 candle	
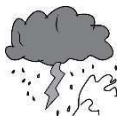 lightning	
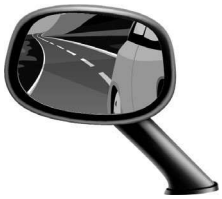 mirror	