Max Marks: 20
Term I

Name: _____
Date: _____

I. Write T for true and F for false statement. /6

1. Microhabitats are always found in forests. _____
2. A log on the ground can be a microhabitat for insects. _____
3. In a food chain, plants get their energy from the sun. _____
4. Humans are always at the end of every food chain. _____
5. Farms are where we get food like milk, eggs, and wheat. _____
6. Chickens on a farm provide us with wool. _____

II. Choose the most appropriate option. /6

1. Where might you find a microhabitat in your garden?
   - On top of the grass
   - Under a log or pile of leaves
   - In the middle of the road

2. What do farmers grow on farms?
   - Cars and trucks
   - Fruits and vegetables
   - Toys and books

3. Which of these animals might live in a microhabitat?
   - A lion
   - A bird
   - An ant

4. In a food chain, what do herbivores eat?
   - Other animals
   - Plants
   - Rocks

5. What do farmers need to help their crops grow?

- Rain and sunlight
- Snow and ice
- Rocks and sand

6. Where does the energy in a food chain usually start?
- The sun
- The ocean
- A rabbit

III. Use the given pictures to complete the food chain.

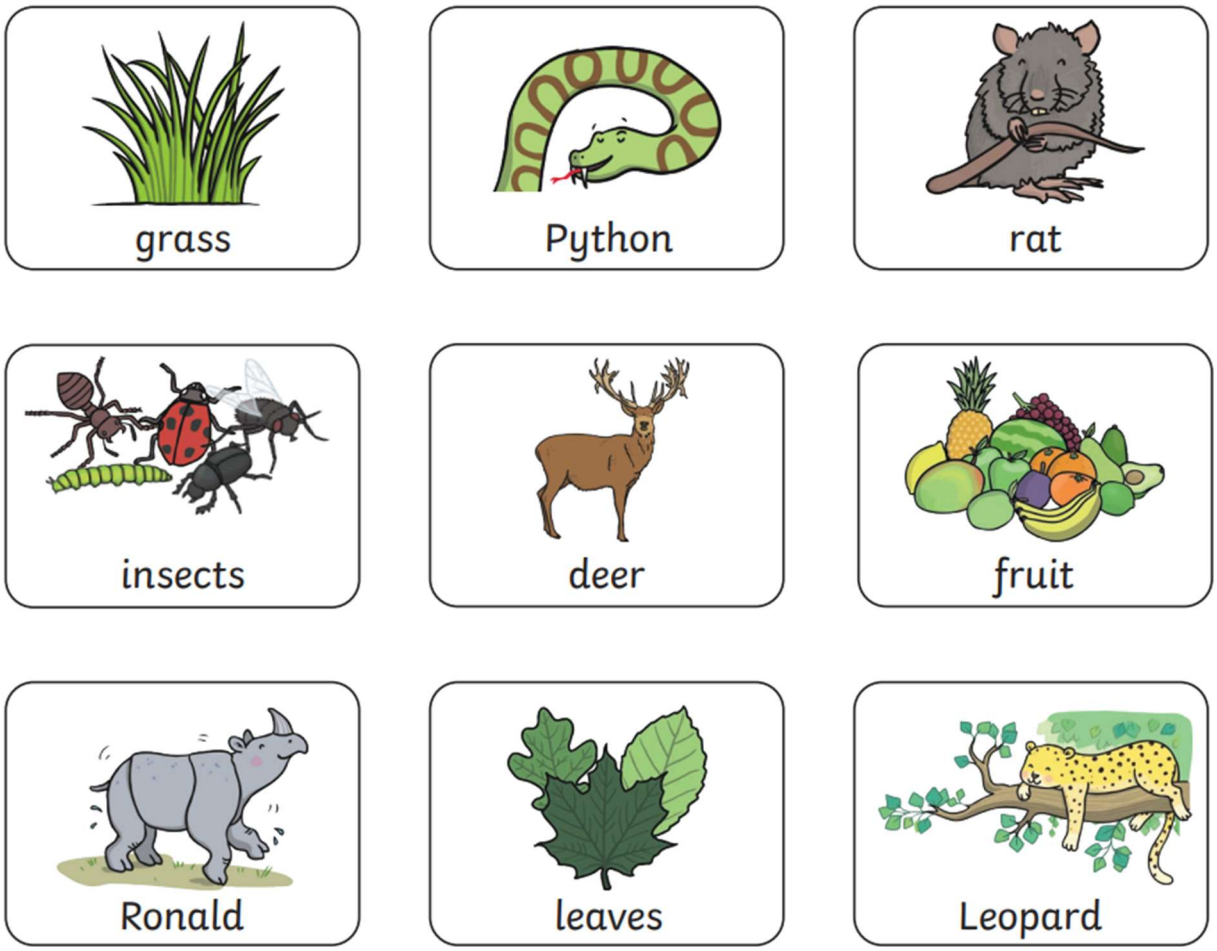

Max Marks: 20
Term I

Name: _____
Date: _____

Write the words correctly in the given boxes to complete the food chain. /6

Ronald the Rhino

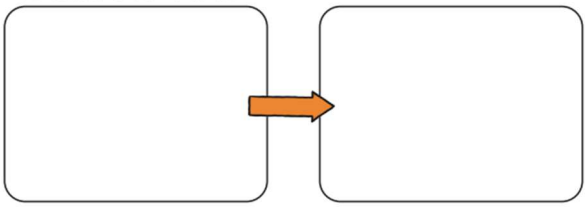

Leopard

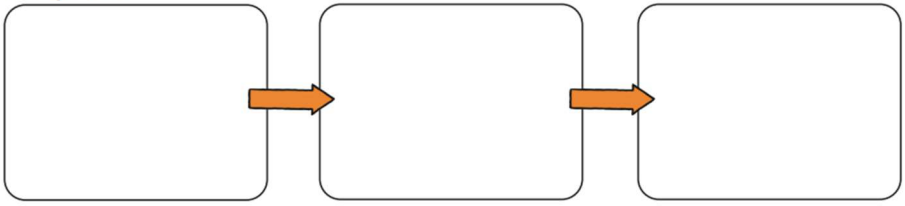

Python

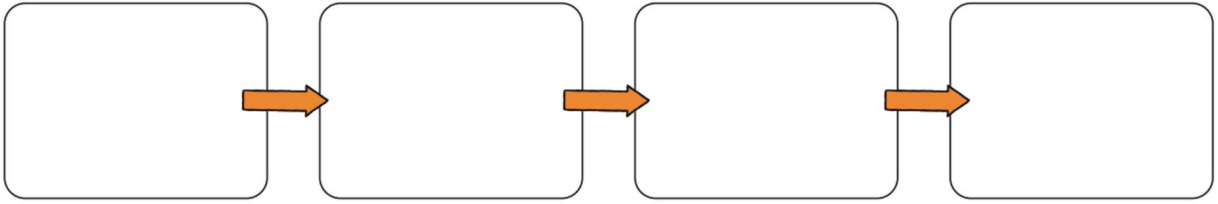

IV. What am I?
Read the clues and guess the farm animal's name. /2

1. I eat grass and people like to drink my milk. _____
2. I live in a coop. My young are hatched. I lay eggs. _____

Teacher's Signature: _____ Parent's Signature: _____