Max Marks: 20 Date:
Term II 2023-24

Name: _____

Formal Formative Test Unit 5 Light

Q1. Examine the light sources listed below, then fill in the blank with "A" for an artificial source of light and "N" for a natural source. / 9 Marks

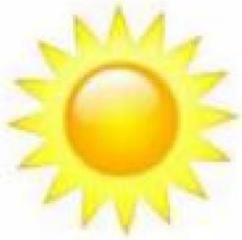 _____	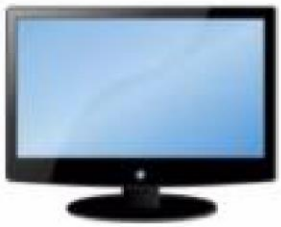 _____	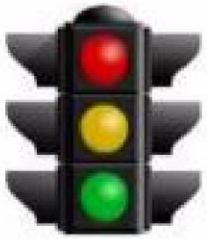 _____
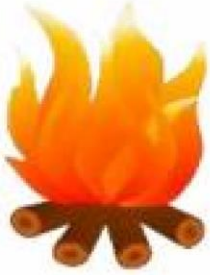 _____	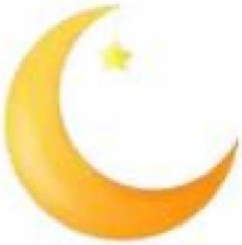 _____	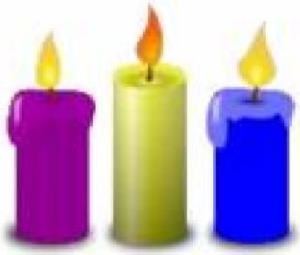 _____
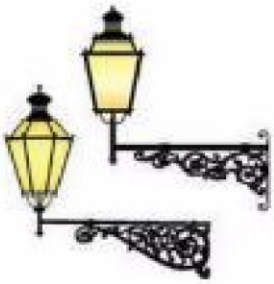 _____	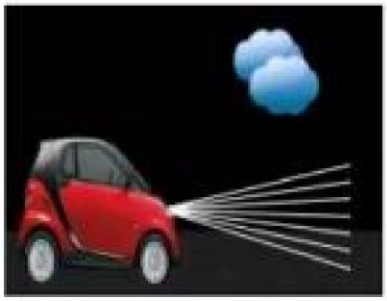 _____	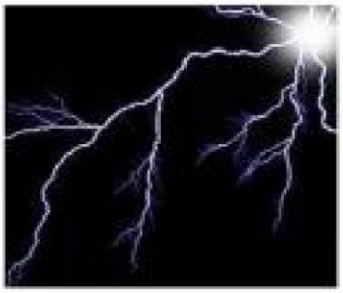 _____

Max Marks: 20 Date:
Term II 2023-24

Name: _____

Q2.

A. Salma packs these items below for her overnight camping trip. She packs everyone into her tent. Which objects will be simple, and which might be difficult for her to see in the dark. Mark the appropriate column

B. . /4 Marks

	easy	hard
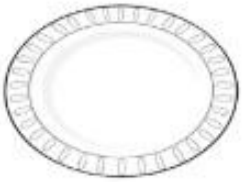		
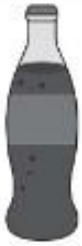		
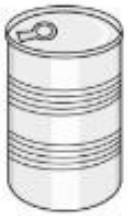		
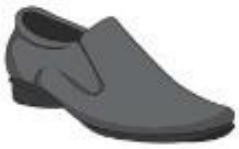		

B. What will be the most visible object at night, and why?

_____ /1 Mark

Name: _____

Max Marks: 20 Date: _____

Term II 2023-24

Q3.

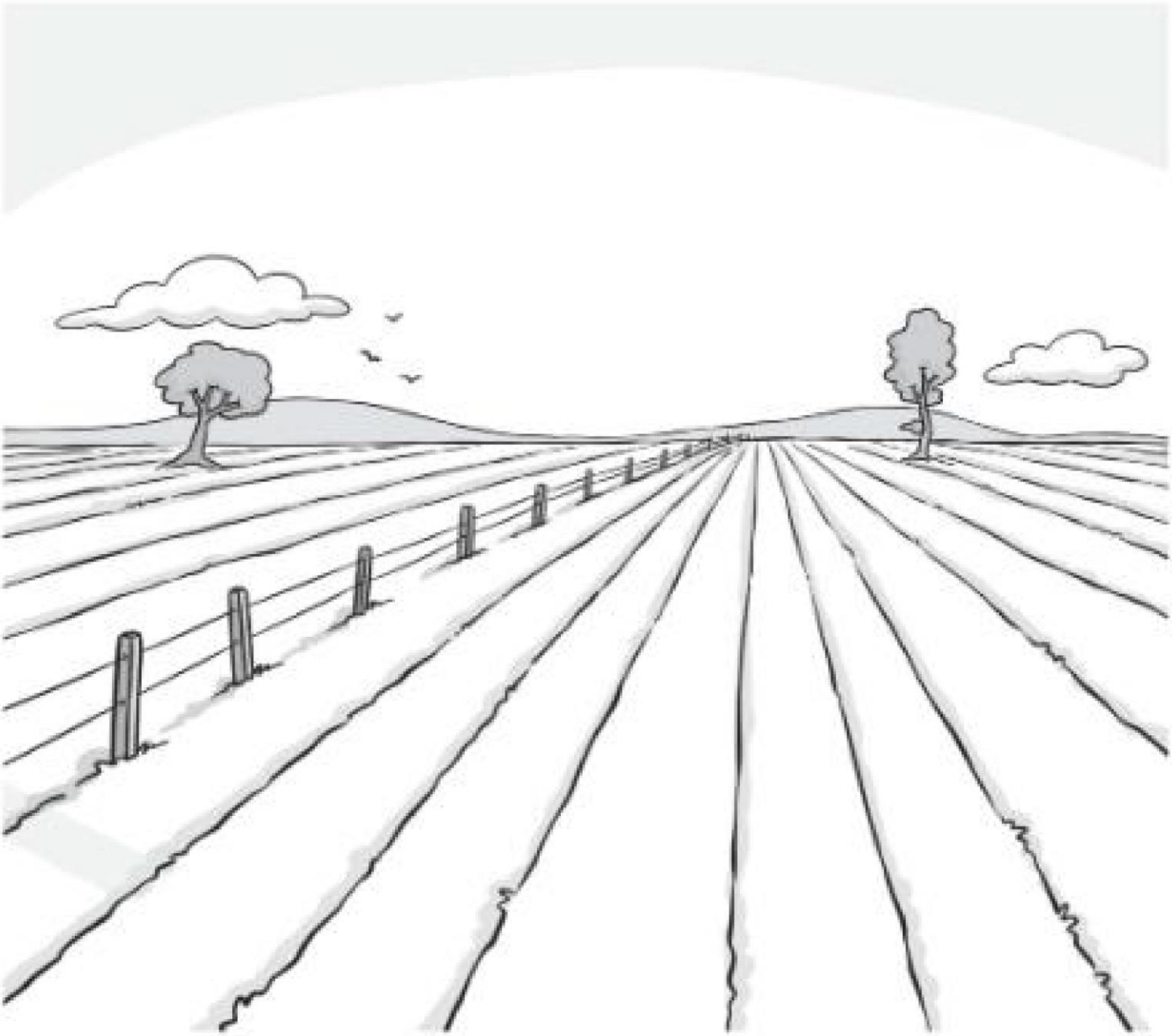

Because of the earth's rotation on its axis, the sun appears to move at different times of the day. Sketch the sun's location. Six Marks:

a. Early Morning b. Noon c. Late Evening

/6 Marks