Day 2: **Describe and visualise common 2-D shapes.**

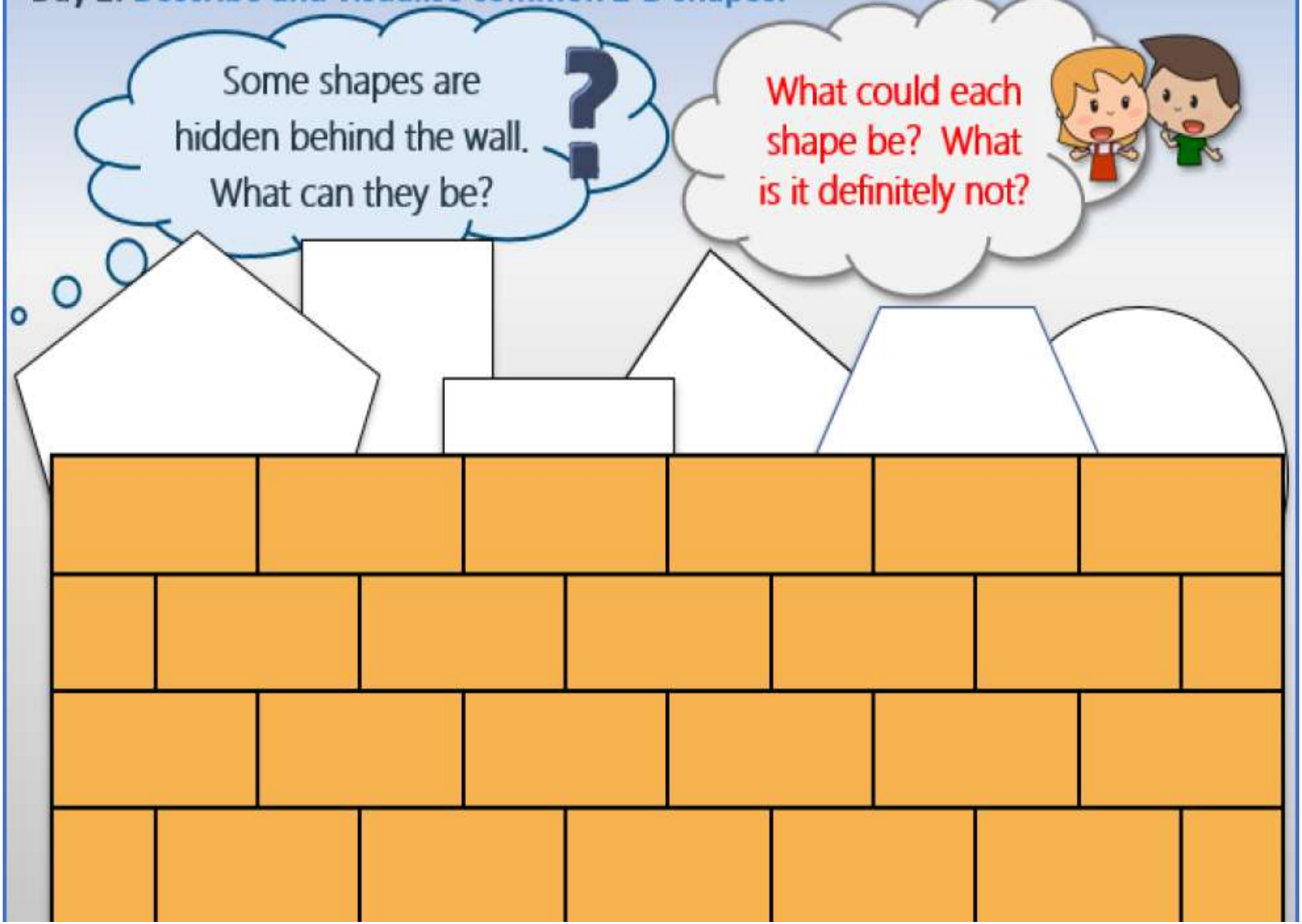

Day 2: Describe and visualise common 2-D shapes.

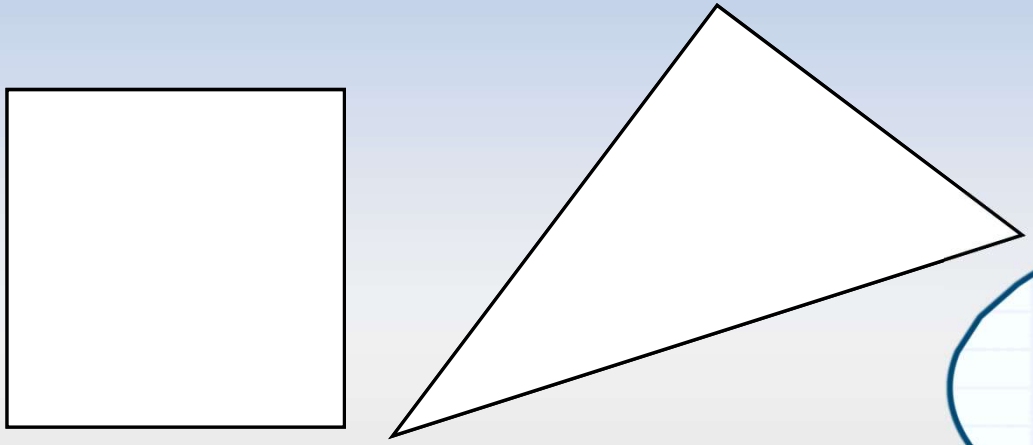

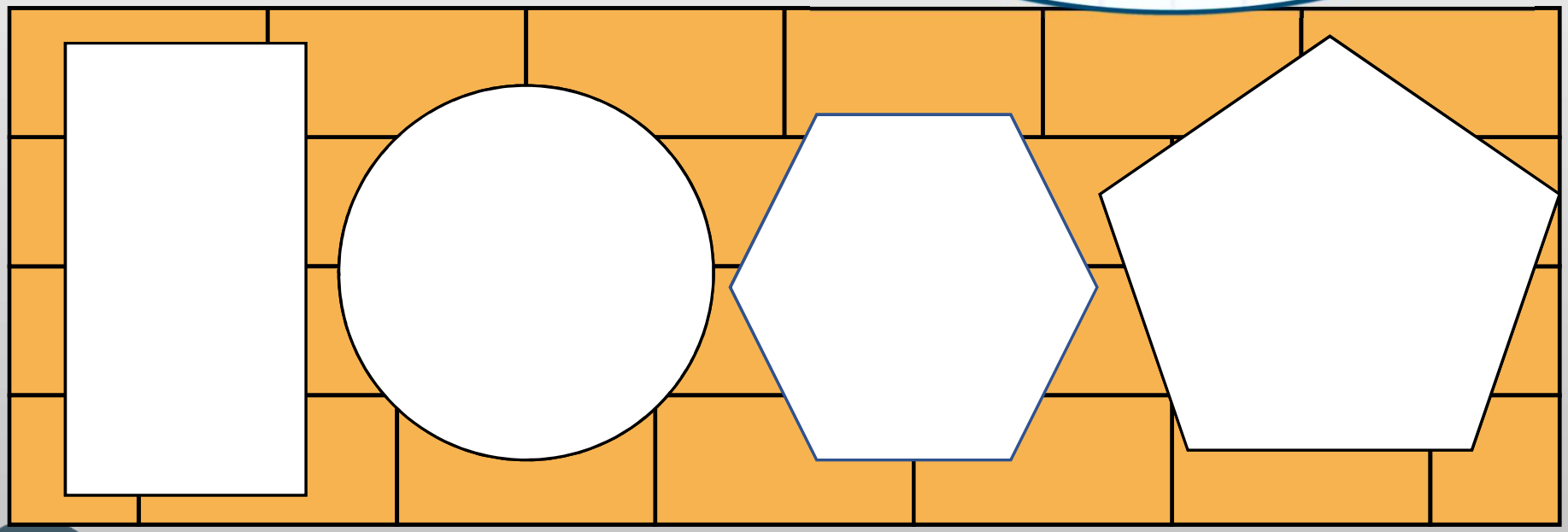

Here are all the shapes!
Can you name them all?