Train journey

Sheet 1

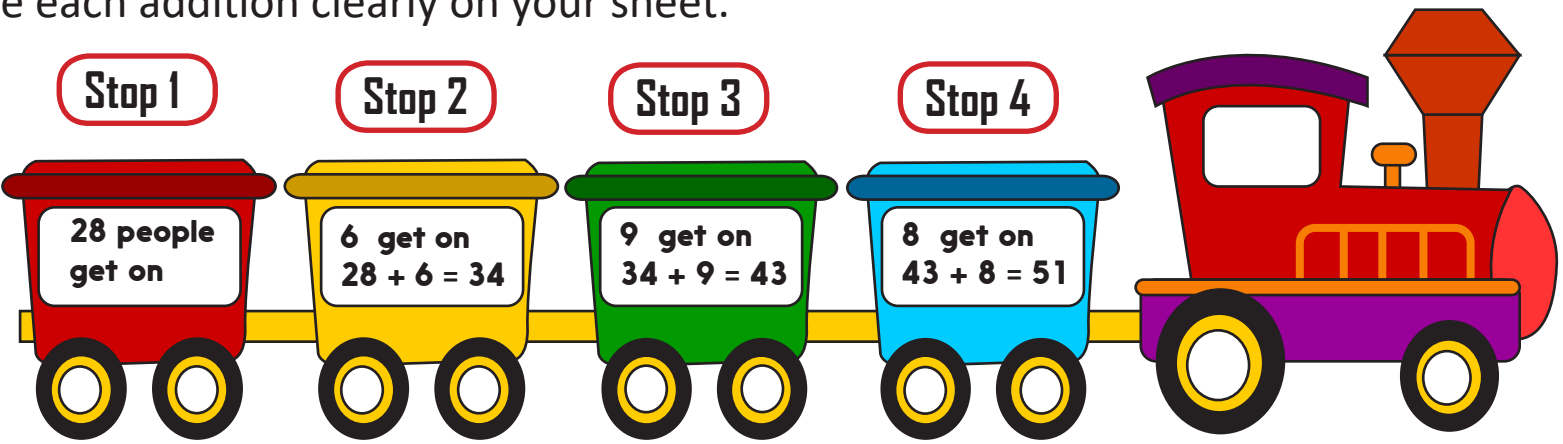

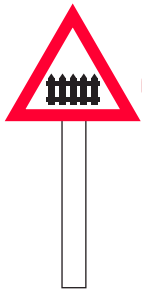

At each stop, more passengers get on the train. Add the number of passengers to each new total. Write each addition clearly on your sheet.

	Stop 1	Stop 2	Stop 3	Stop 4
Journey 2	45 get on	8 get on	5 get on	6 get on
Journey 3	67 get on	6 get on	6 get on	8 get on
Journey 4	55 get on	6 get on	7 get on	6 get on

Challenge

Start number is 45. End number is 80. Which of these three numbers can be repeatedly added to 45 to get from start to end?

6 7 8

© Hamilton Trust

Train journey

Sheet 1 continued

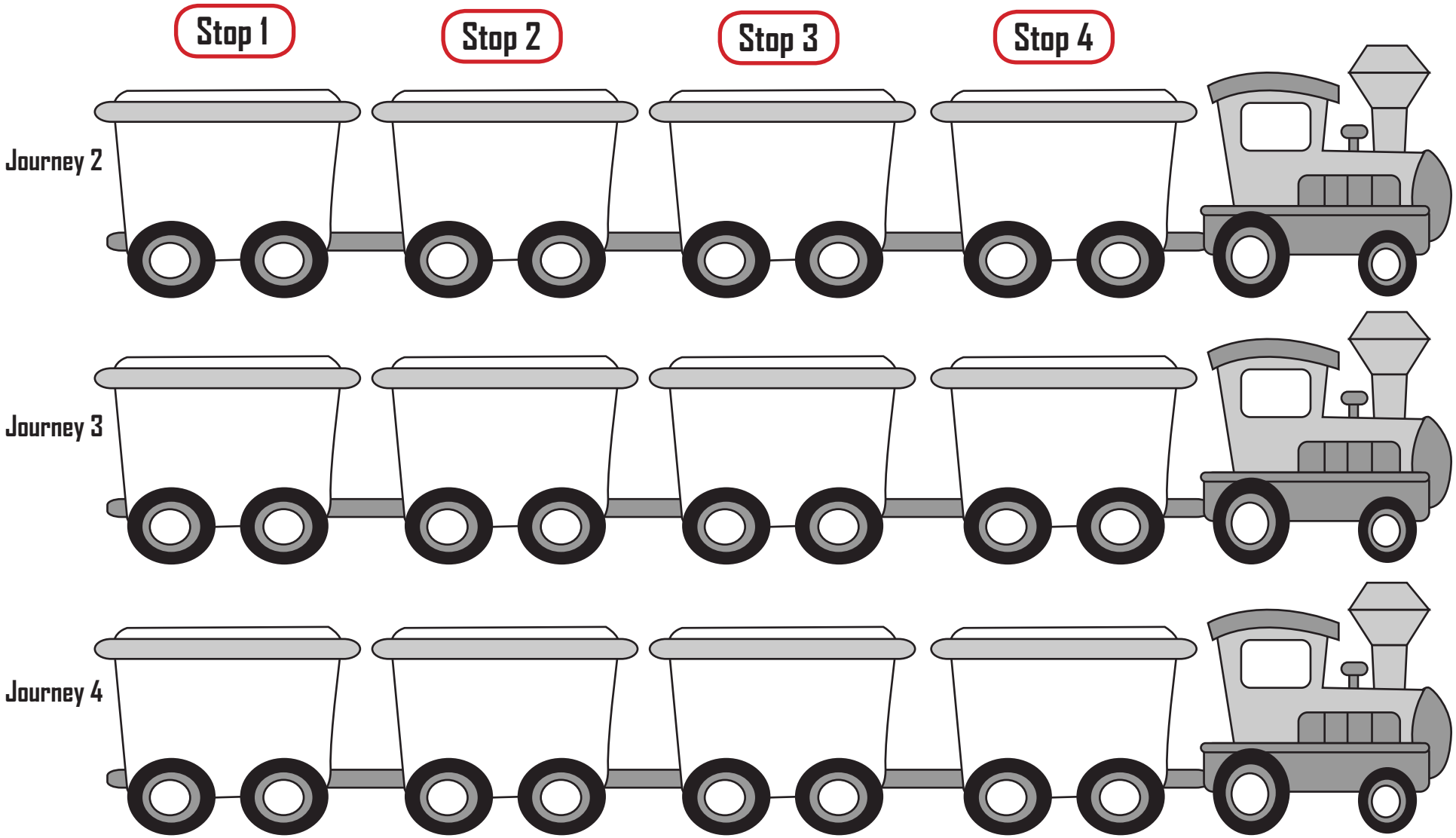

© Hamilton Trust