Year 1 Autumn Maths Block Assessments:
Money

1 What is the **total value** of these pairs of coins?

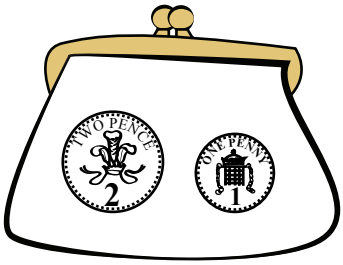

Total ____ p

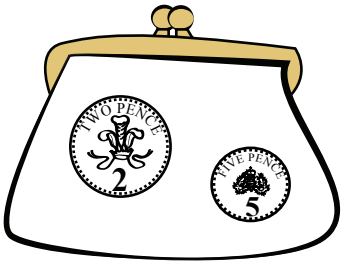

Total ____ p

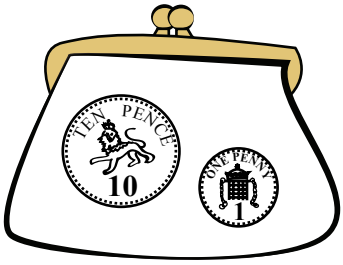

Total ____ p

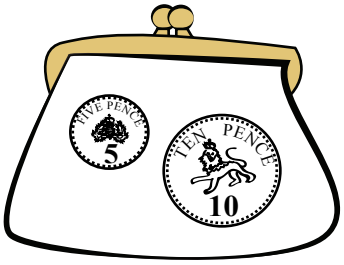

Total ____ p

4 marks

2

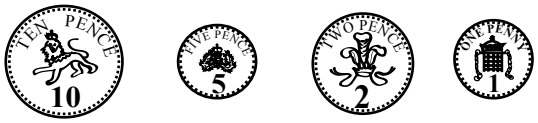

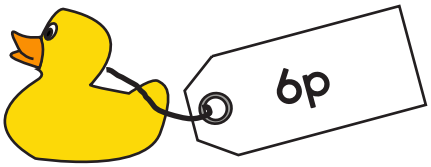

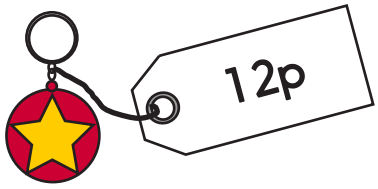

Which **2 coins** will you use to pay for each thing?

2 marks

© Hamilton Trust

Year 1 Autumn Maths Block Assessments:
Money

3

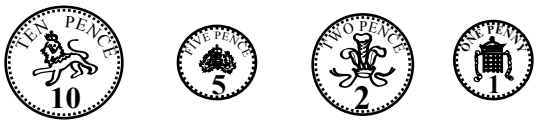

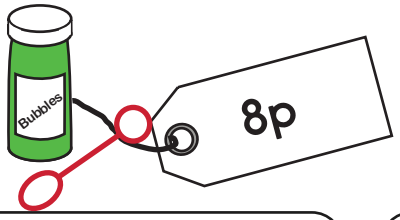

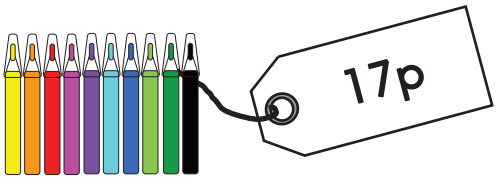

Which **3 coins** will you use to pay for each thing?

2 marks

4

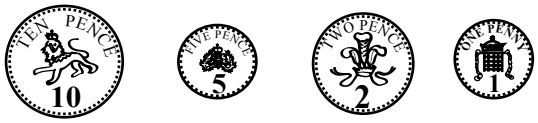

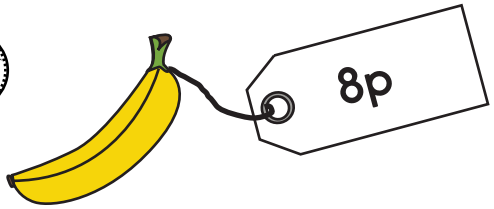

Peter gives the shopkeeper 10p, **which coin** will he get back in change?

1 mark

5

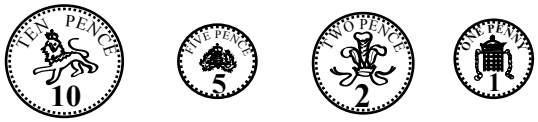

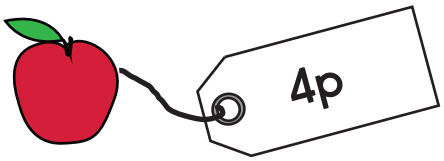

Peter gives the shopkeeper 10p, **which 2 coins** will he get back in change?

1 mark

Total /10 =

© Hamilton Trust