Swapping coins

Sheet 1

What can you swap these coins for?	Draw one coin
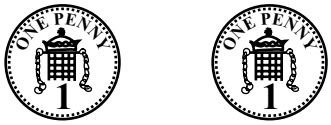	
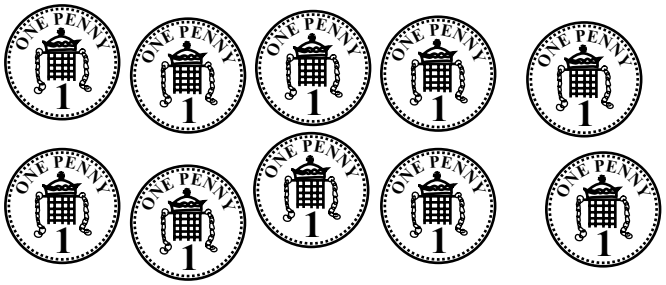	
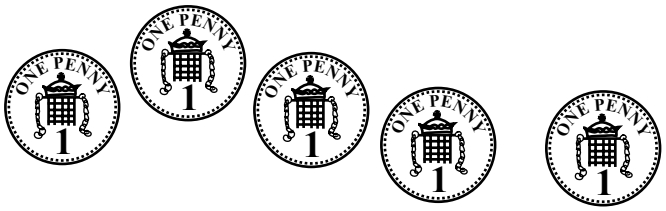	
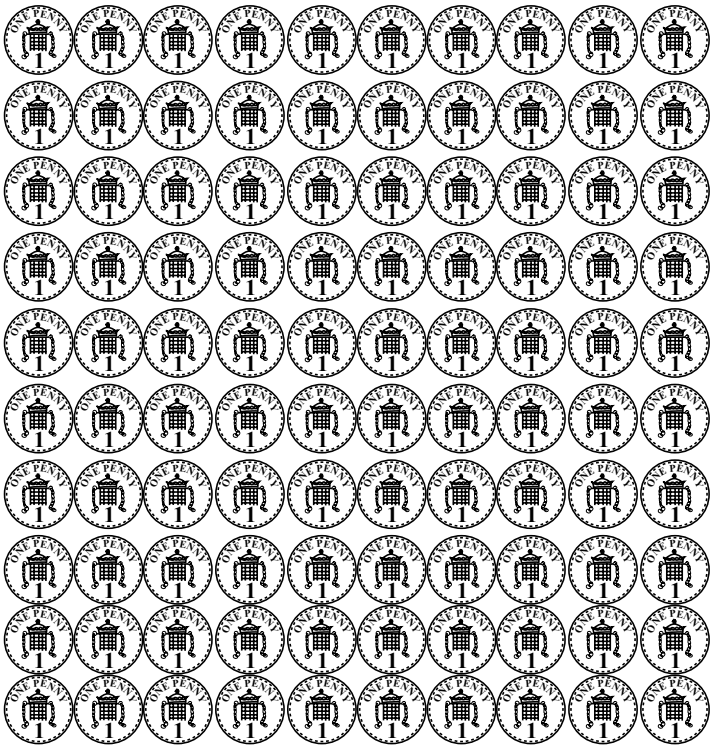	

Challenge

Ann swapped 5 coins all the same for a 10p coin. What were her coins?

© Hamilton Trust

Swapping coins

Sheet 2

What can you swap these coins for?	Draw one coin
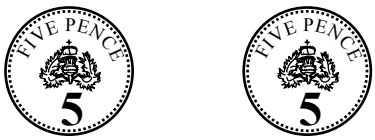	
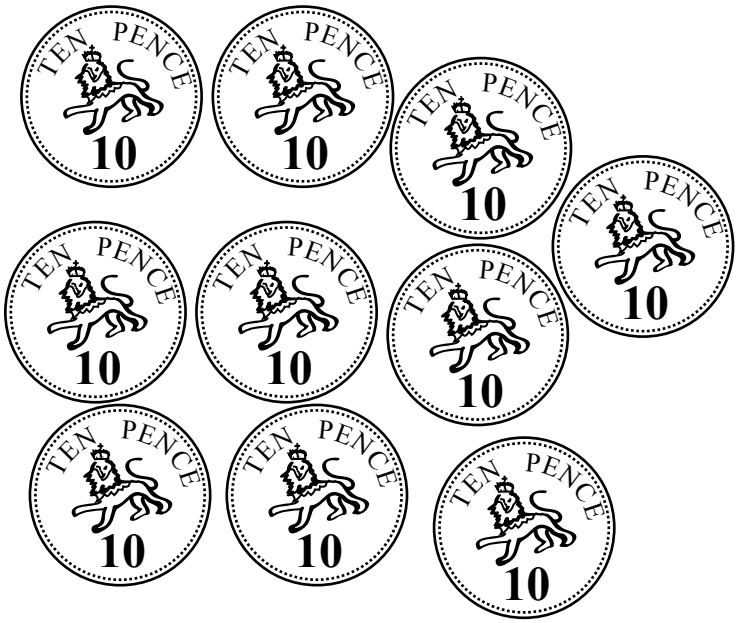	
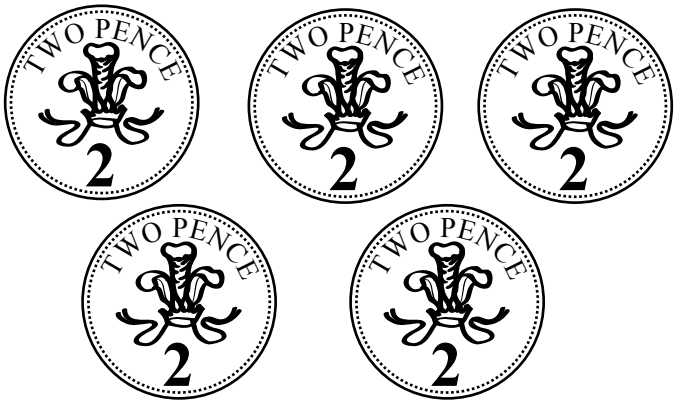	
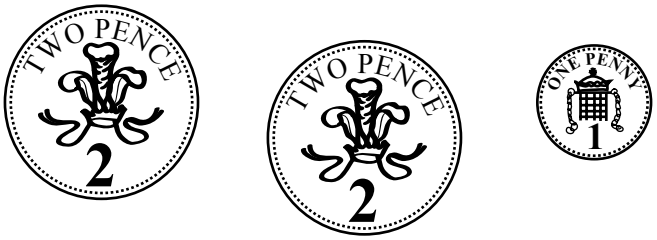	

Challenge

Ann swapped 5 coins all the same for a 10p coin. What were her coins?

© Hamilton Trust

Smallest change

Sheet 3

The shopkeeper wants to give back as few coins as possible in his change. What coins could he use for these amounts?

Change	Draw coins
7p	
13p	
24p	
15p	
18p	

Challenge

Ann had 5 coins which were all the same. She swapped them for one silver coin. What were her five coins?

© Hamilton Trust