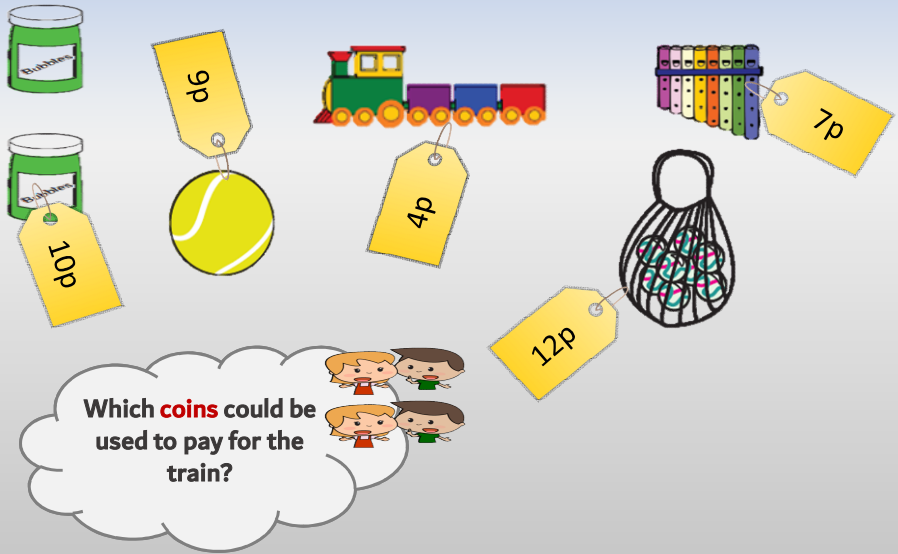

Day 3: Use combinations of 1p, 2p, 5p and 10p coins to pay for items.

© hamilton-trust.org.uk

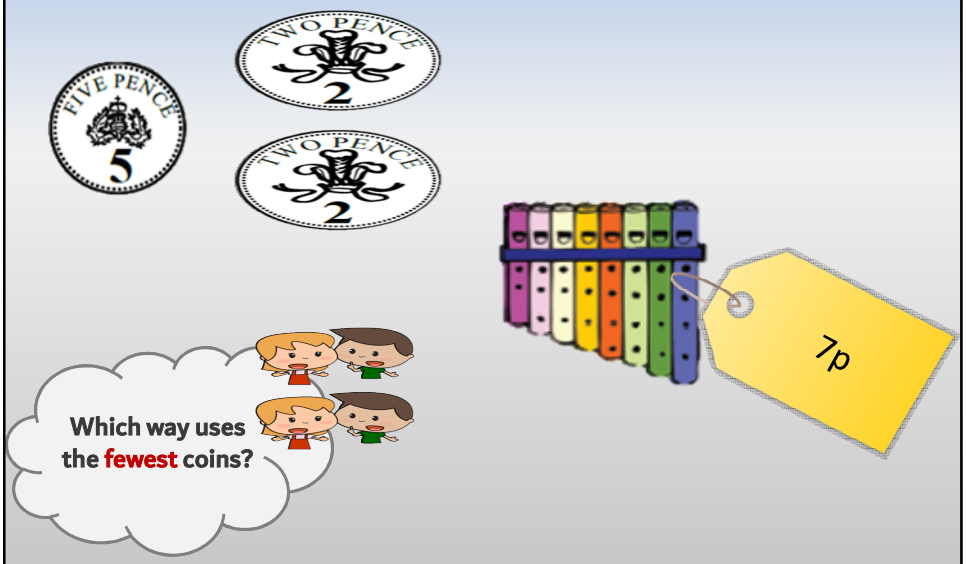

Day 3: Use combinations of 1p, 2p, 5p and 10p coins to pay for items.

© hamilton-trust.org.uk