Year 2 Autumn Maths Block Assessments:
Place Value and Money

1 Circle the **largest** number.

54 60 16

1 mark

2 Circle the **smallest** number.

70 42 28

1 mark

3 Write a number **between** 35 and 53.

35 ☐ 53

1 mark

4 Write the correct symbol **between** each pair of numbers: < or > or =

90 ☐ 9

52 ☐ 61

2 marks

5 Write the **multiples of 10** that lie either side of this number:

☐ 13 ☐

☐ 77 ☐

2 marks

6 Continue the sequence, counting in **10s**.

5, 15, 25, ☐, ☐, ☐

1 mark

© Hamilton Trust

7

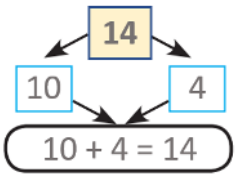

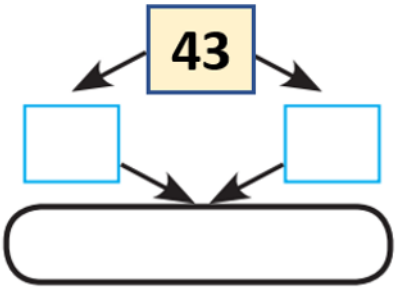

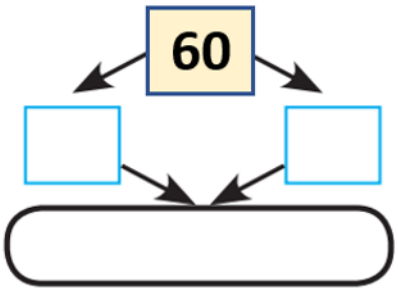

Split these numbers into 10s and 1s. Write a place value addition for each.

Example

2 marks

8

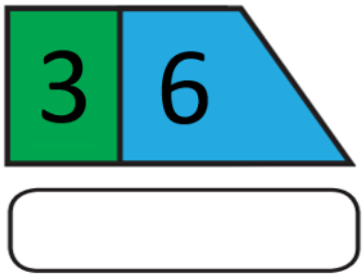

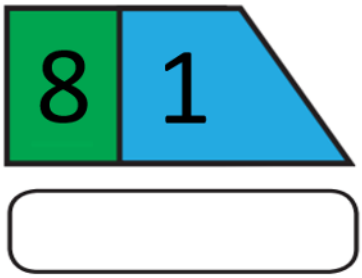

Split, then write a place value addition for each.

2 marks

9 Write the **missing number**.

30 + 8 =

57 - 7 =

2 marks

10 Write the totals of these coins.

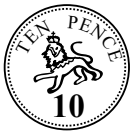

+

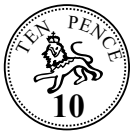

=

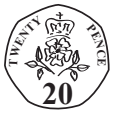

+

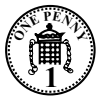

+

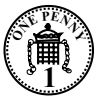

+

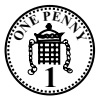

=

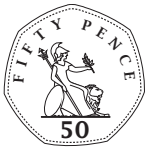

+

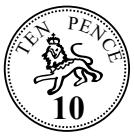

=

3 marks

© Hamilton Trust

11

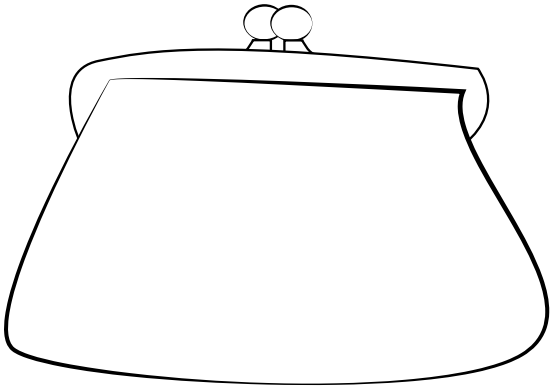

Draw coins in the purse to make **47p**.

1 mark

12 **How much** does the bag of shopping **cost?**

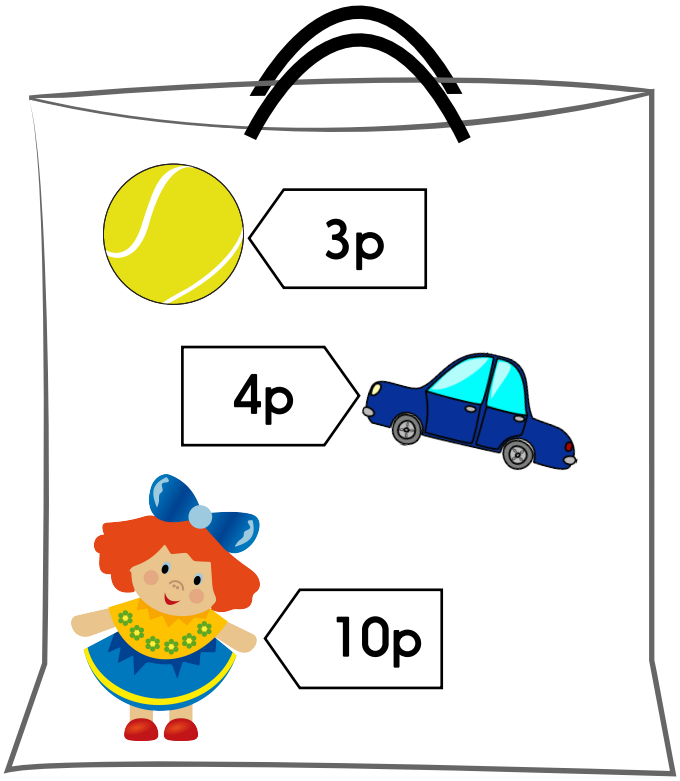

1 mark

13 How much **change** from 20p**?**

change =

1 mark

Total / 20 =

© Hamilton Trust