Place value - money

Sheet 1

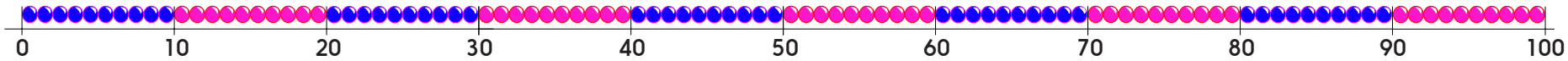

Find the missing amounts.

20p	
11p	

20p	
	7p

20p	
8p	

5p	15p

20p	
14p	

3p	17p

Challenge

Which coins are needed to make 9p? Which coins are needed to make 17p?

© Hamilton Trust

Place value - money

Sheet 2

Find the missing amounts.

20p	
13p	

40p	
17p	

50p	
	20p

30p	
	16p

15p	25p

19p	21p

Challenge

Which coins will I need to give change from 20p if you buy a pen costing 11p?

© Hamilton Trust

Place value - money

Sheet 3

Find the missing amounts.

16p + ☐ = 30p

10p + ☐ = 50p

30p - ☐ = 11p

20p - ☐ = 3p

18p + ☐ = 30p

21p + ☐ = 40p

30p - ☐ = 12p

40p - ☐ = 15p

30p + ☐ = 50p

☐ + 12p = 30p

☐ - 8p = 22p

Challenge

Which coins will I need to give change from 50p if I buy a pen costing 13p?

Which coins will I need to give change from 40p if I buy a pen costing 11p and a ruler costing 12p?

© Hamilton Trust