2-digit numbers and number sentences

Sheet 1

Help the PV machine to sort these numbers into tens and ones. Write the number sentence in the box below.

57 → 50, 7 → 50 + 7 = 57

39 →

21 →

68 →

92 →

77 →

80 →

53 →

Here are some price tags from a toy shop. Using 10p and 1p coins, write down those needed to pay for each item.

17p

45p

38p

Challenge

How would you pay for all three items? Suggest two different ways.

© Hamilton Trust