Counting on

Sheet 1

Count on from the first number.
Write the total on the dice.

1. 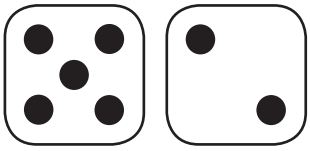 Total

2. 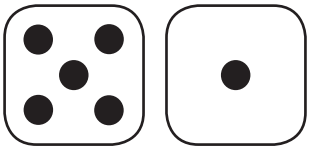 Total

3. 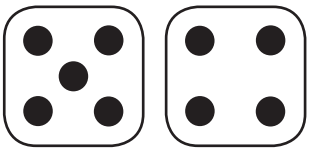 Total

4. 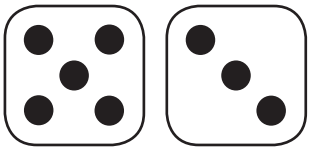 Total

5. 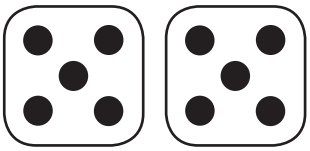 Total

6. 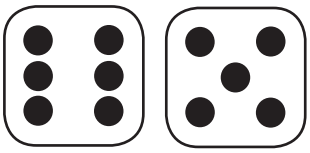 Total

© Hamilton Trust

Counting on

Sheet 2

Count on from the first number.
Write the total.

1. 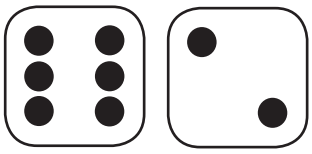 Total

2. 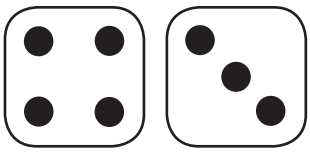 Total

3. 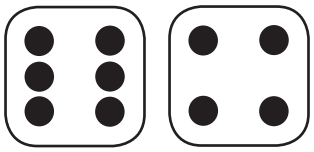 Total

4. 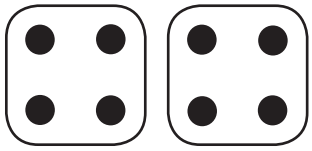 Total

5. 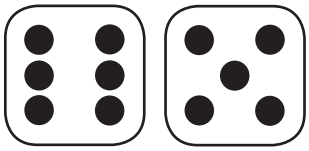 Total

6. 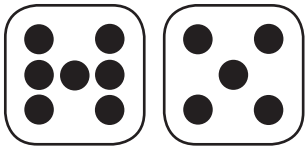 Total

Challenge

How many dominoes can you find where the sum created is 6 + [_] ?

© Hamilton Trust