Missing numbers to 100

Sheet 1

Find the missing numbers on the snakes.

1.

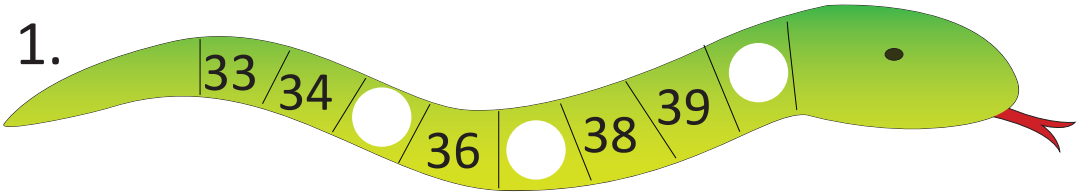

2.

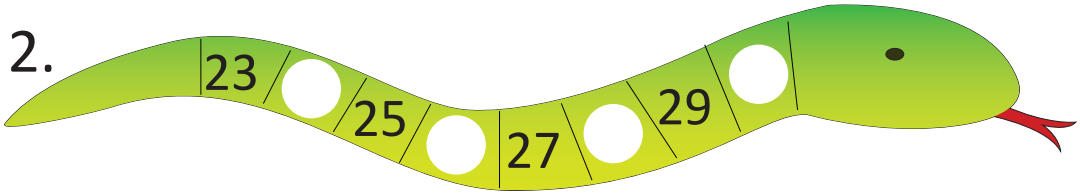

3.

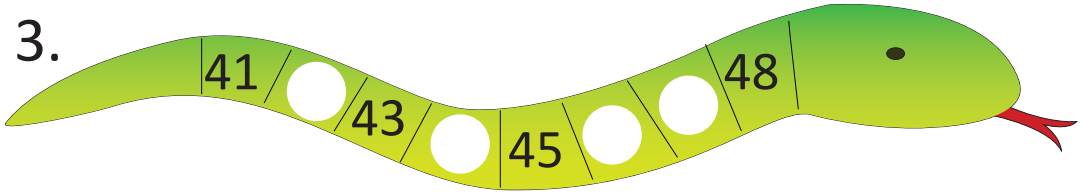

4.

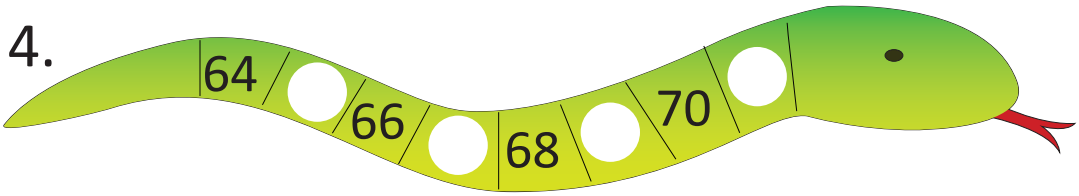

5.

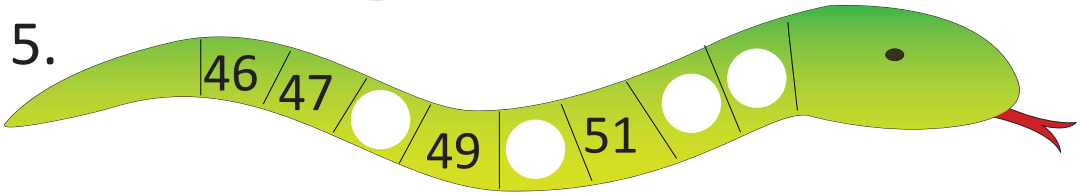

6.

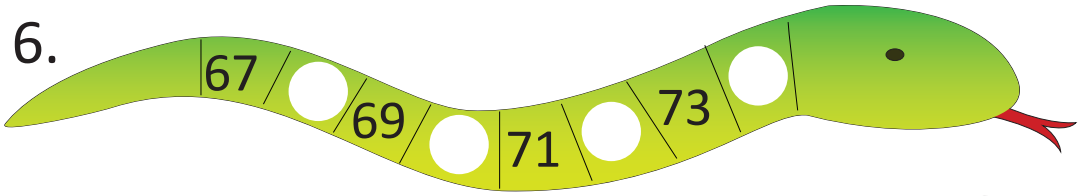

7.

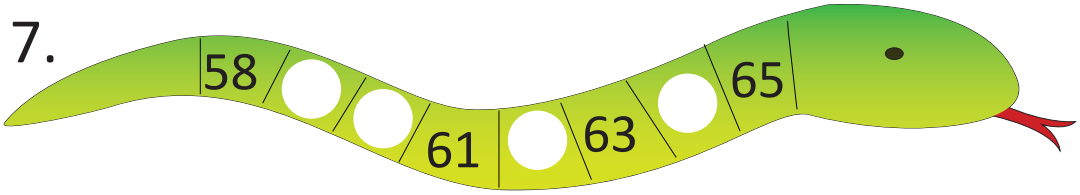

8.

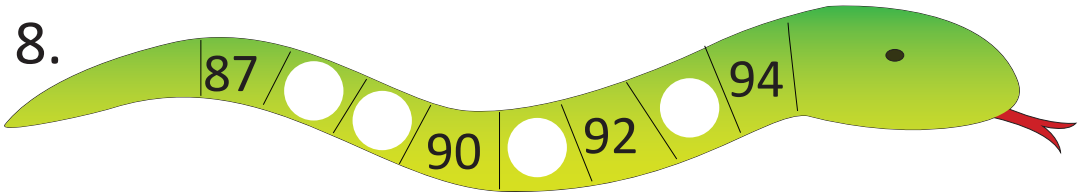

© Hamilton Trust

Missing numbers to 100

Sheet 2

Find the missing numbers on the snakes.

1. 55 ◯ 57 ◯ ◯ 60 ◯ ◯

2. 67 ◯ 69 ◯ ◯ 72 ◯ 74

3. ◯ 85 ◯ 87 88 ◯ ◯ ◯

4. ◯ ◯ 76 ◯ 78 ◯ ◯ 81

5. 64 ◯ 62 ◯ 60 ◯ 58 ◯

6. 52 ◯ 50 ◯ 48 ◯ 46 ◯

7. 96 ◯ ◯ 93 ◯ 91 ◯ ◯

8. 81 ◯ ◯ 78 ◯ 76 ◯ 74

Challenge

What number is in the middle between 41 and 51? ◯

© Hamilton Trust