How many objects?

Sheet 1

Can you estimate how many objects are in each box? Can you count them to check?

I estimate ☐ I counted ☐

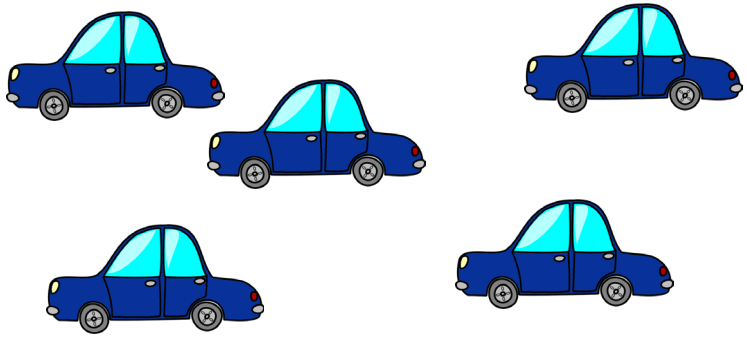

I estimate ☐ I counted ☐

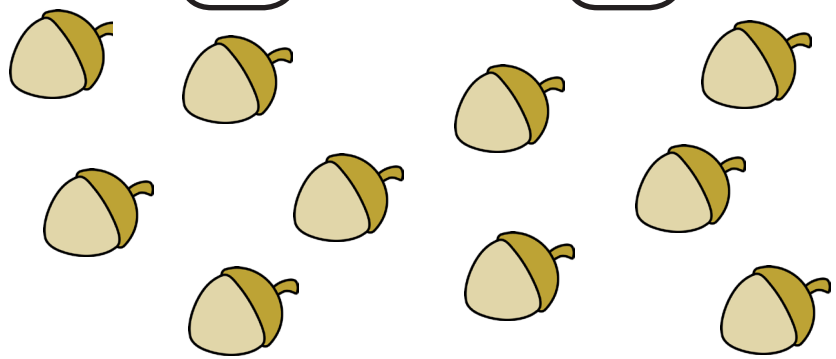

I estimate ☐ I counted ☐

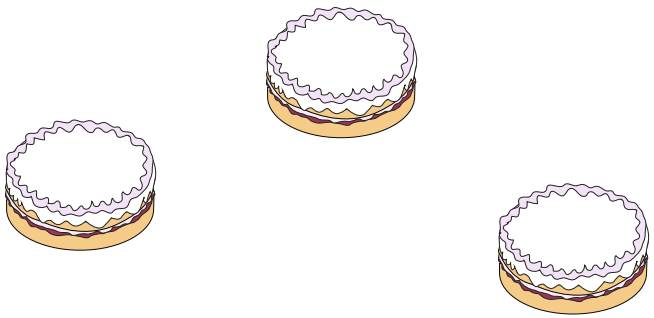

I estimate ☐ I counted ☐

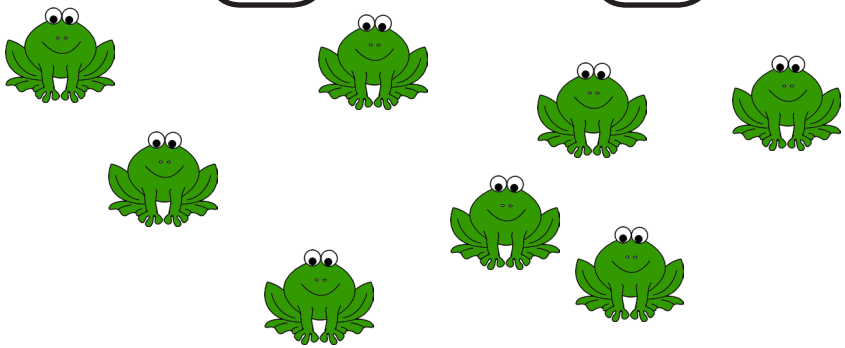

© Hamilton Trust

How many objects?

Sheet 2

Can you estimate how many objects are in each box? Can you count them to check?

I estimate ☐ Actual ☐

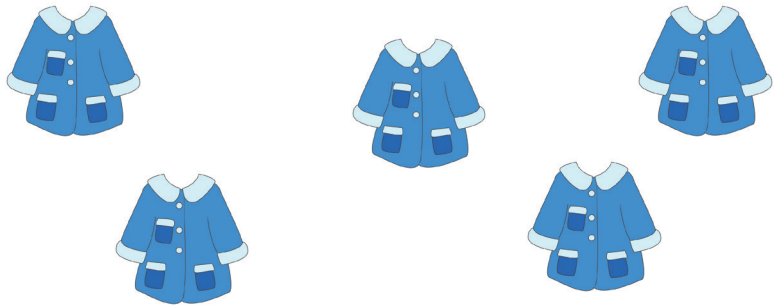

I estimate ☐ Actual ☐

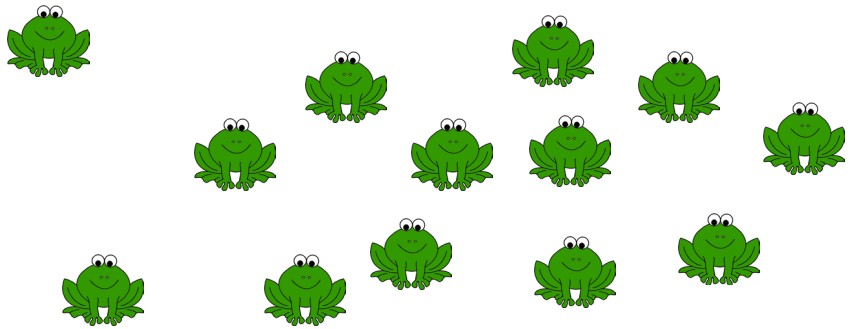

I estimate ☐ Actual ☐

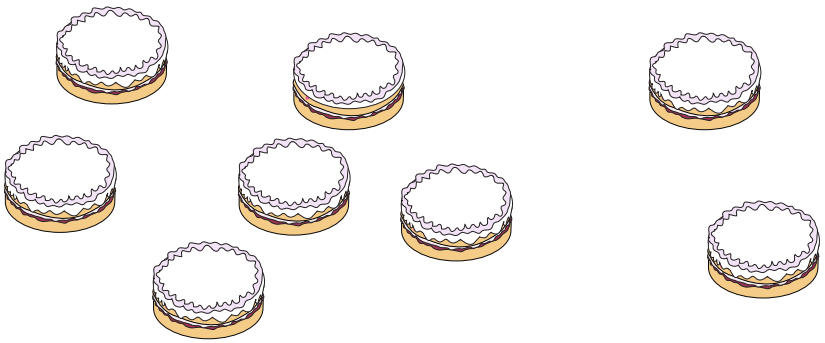

I estimate ☐ Actual ☐

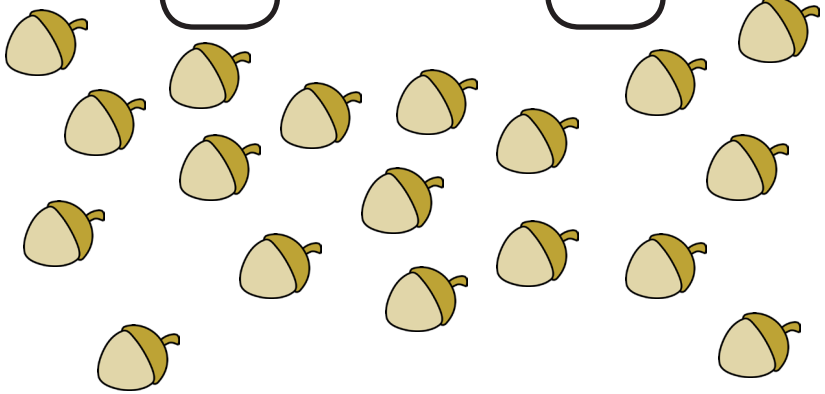

© Hamilton Trust

How many objects?

Sheet 3

Can you estimate how many objects are in each box? Can you count them to check?

I estimate ☐ Actual ☐

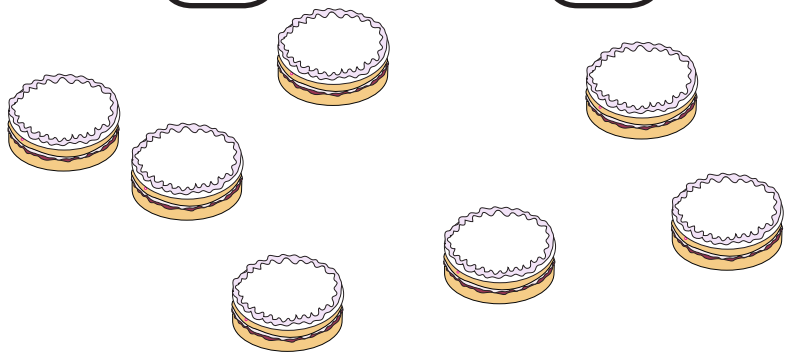

I estimate ☐ Actual ☐

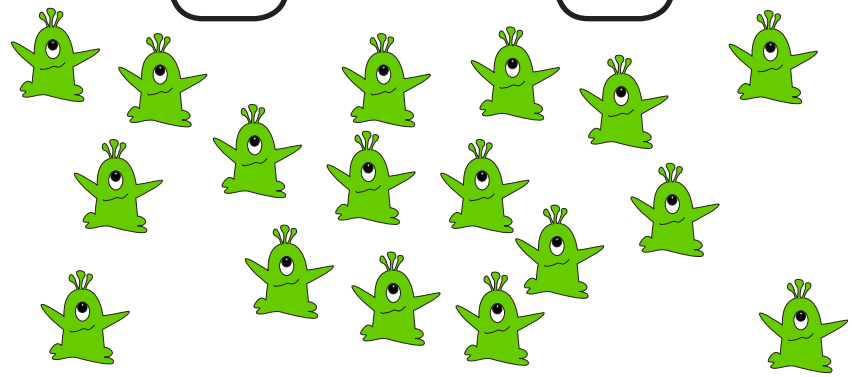

I estimate ☐ Actual ☐

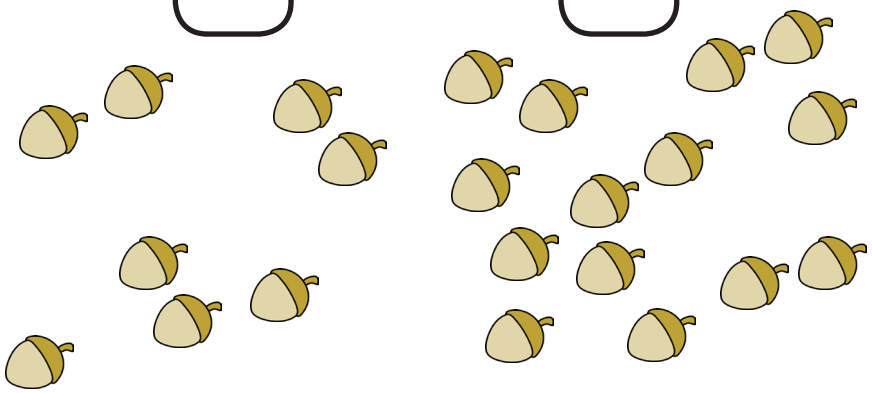

I estimate ☐ Actual ☐

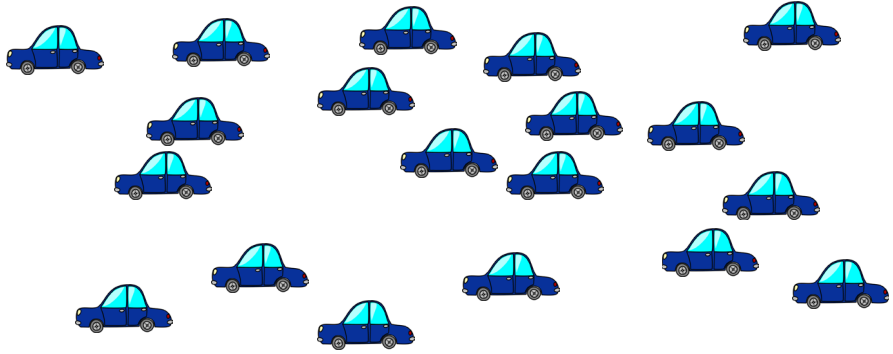

© Hamilton Trust

Number line

Sheet 4

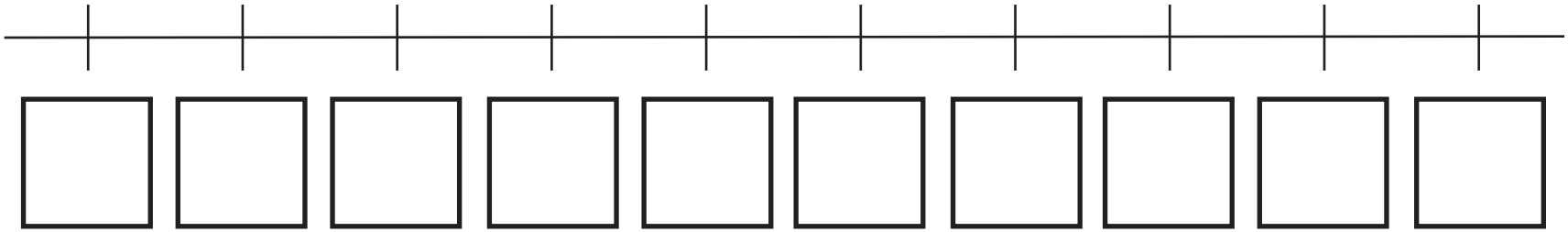

Cut out the numbers and order them to make your own number line.

4 1 6 2 8

9 7 10 3 5

© Hamilton Trust

Number line

Sheet 5

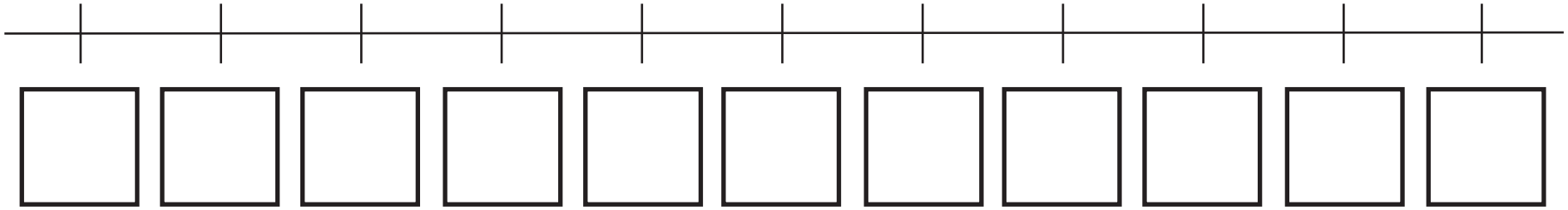

Cut out the numbers and order them to make your own number line.

11 16 13 10 20 14

17 19 15 12 18

© Hamilton Trust

Number line

Sheet 6

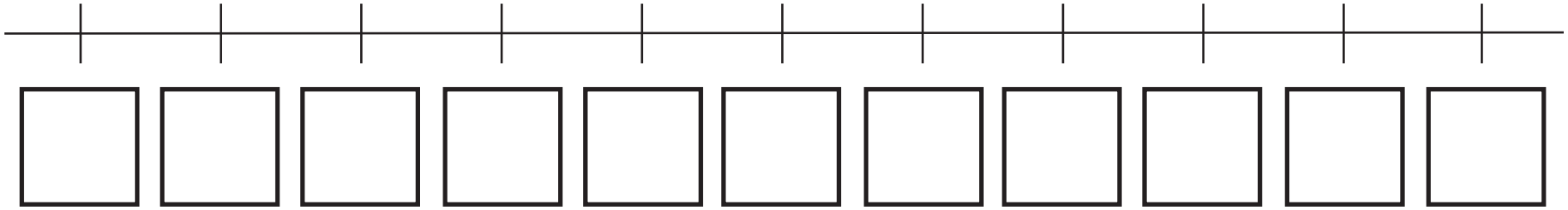

Cut out the numbers and order them to make your own number line.

21 26 23 30 20 24

27 29 25 22 28

© Hamilton Trust