Cube snakes

Sheet 1

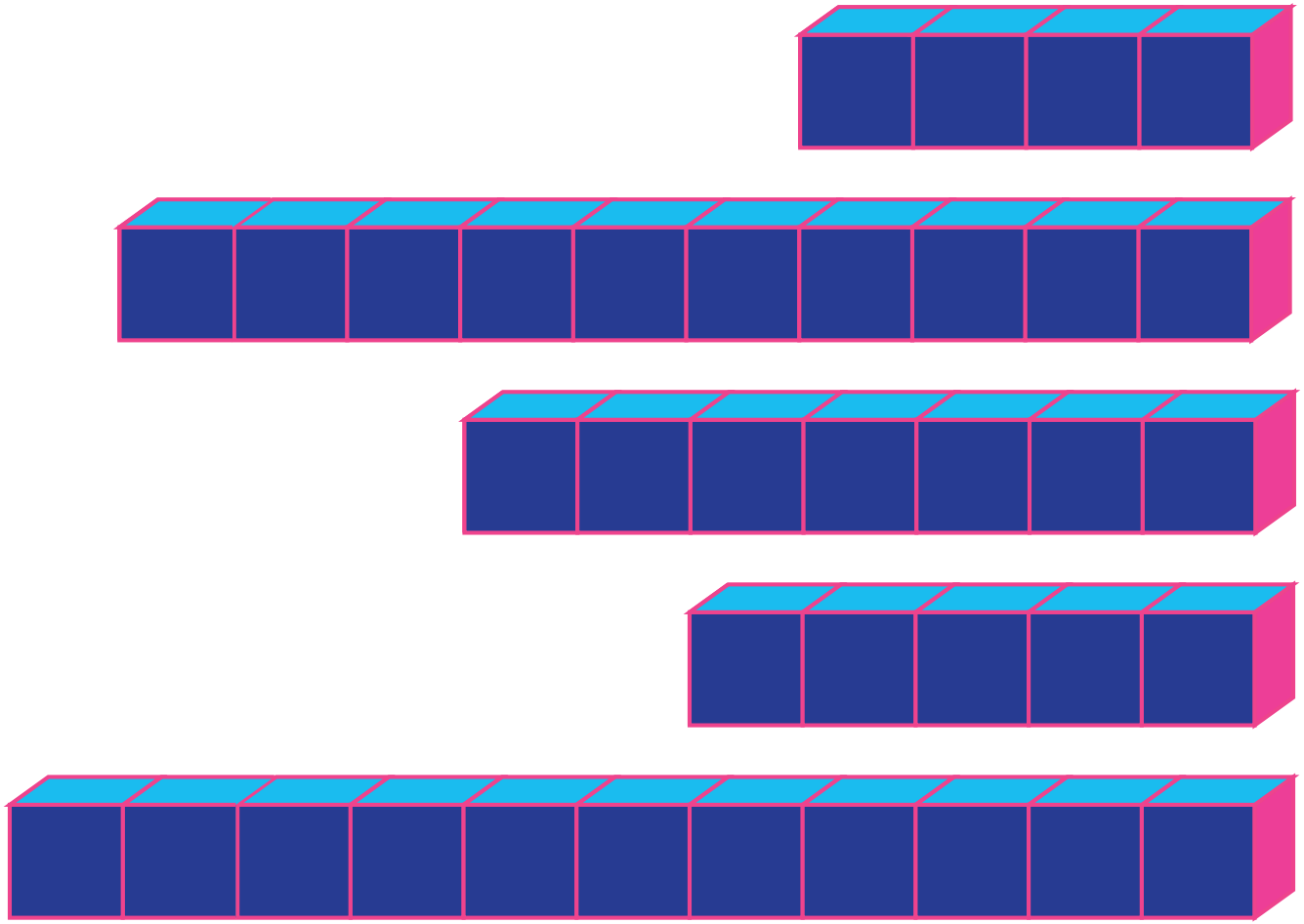

Count how many cubes long the snakes are.

© Hamilton Trust

Cube snakes

Sheet 2

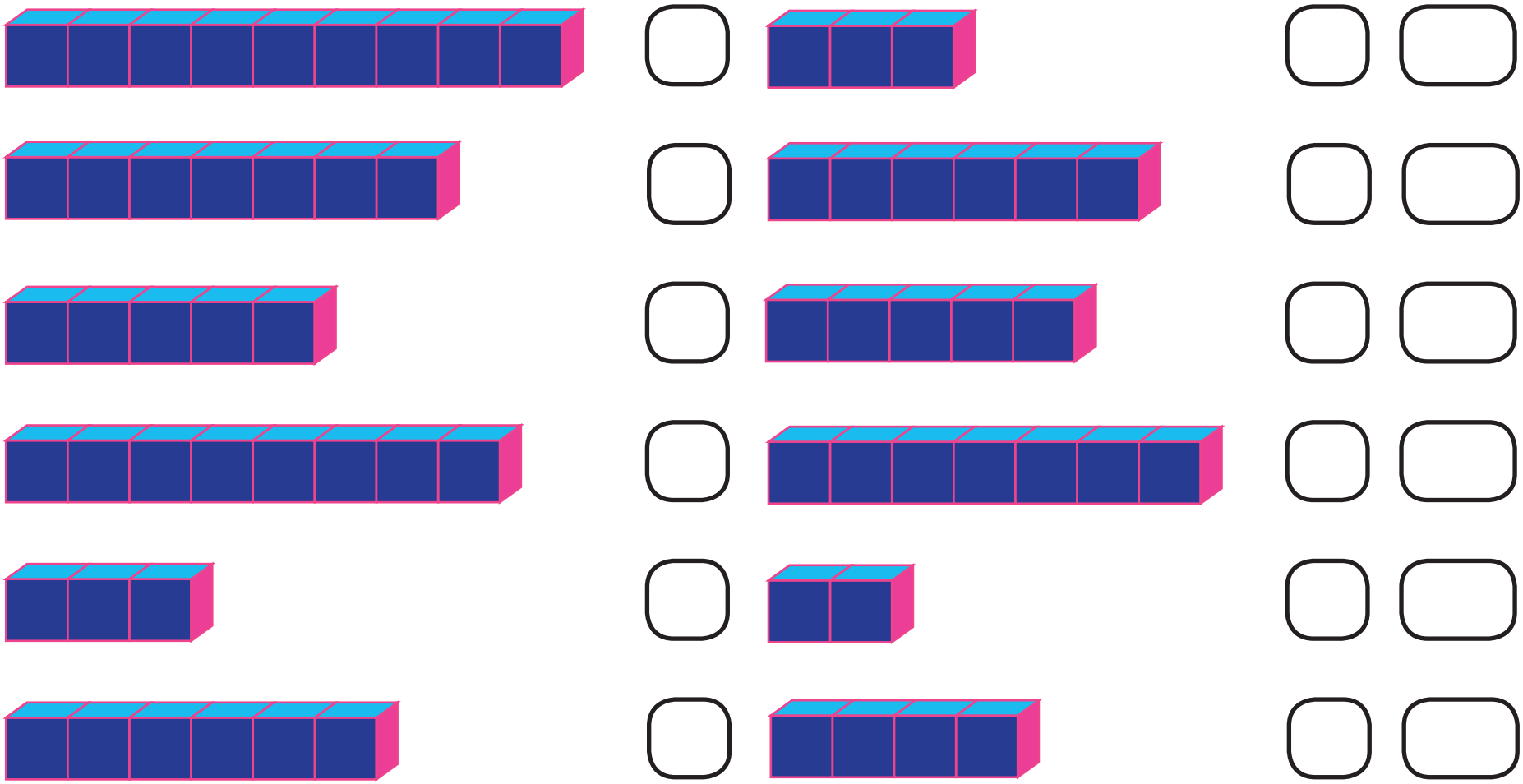

Count how many cubes long each snake is.

Altogether

© Hamilton Trust

Cube snakes

Sheet 3

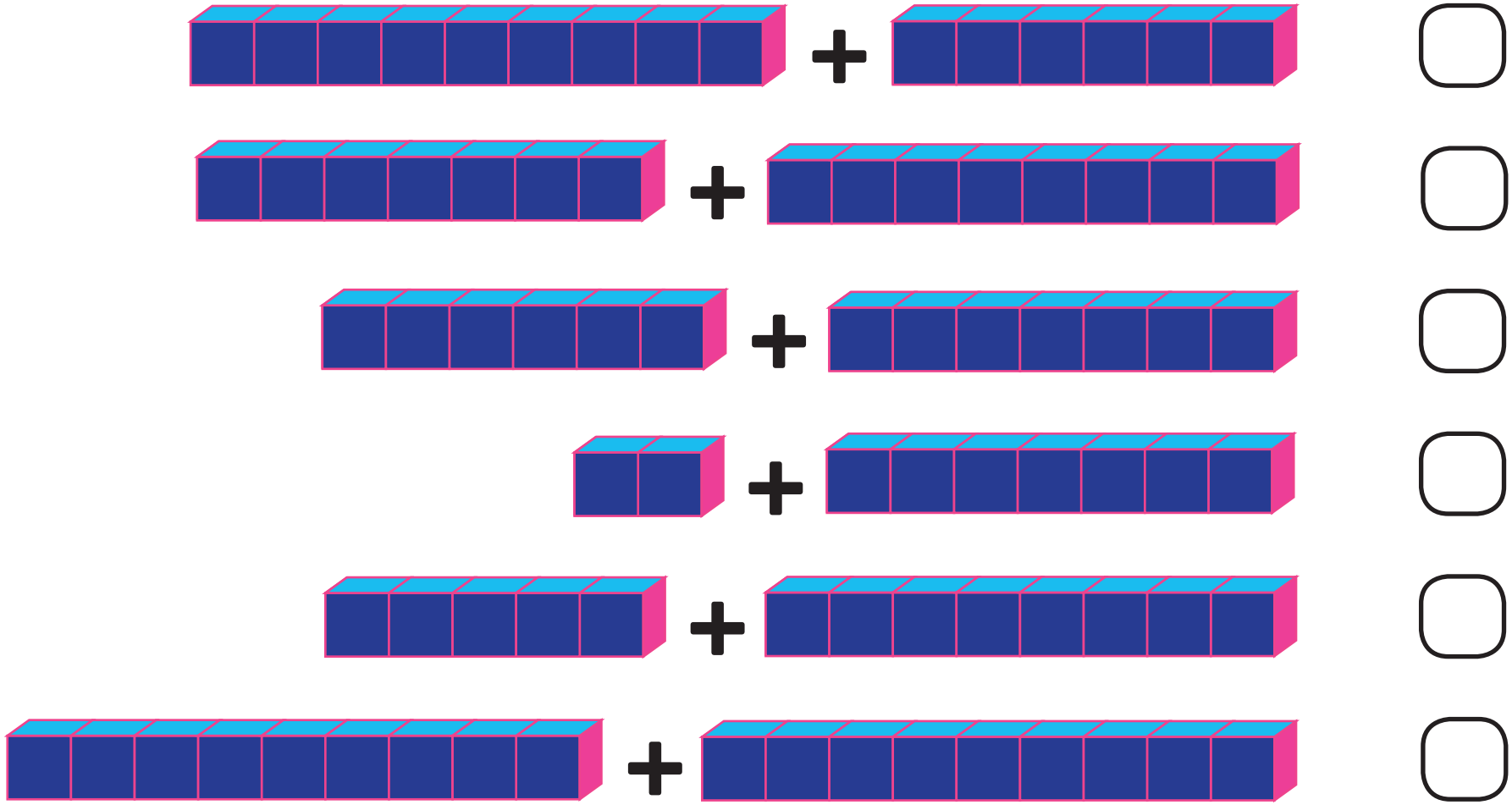

Cubes to add together:

© Hamilton Trust