Finding change

Sheet 1

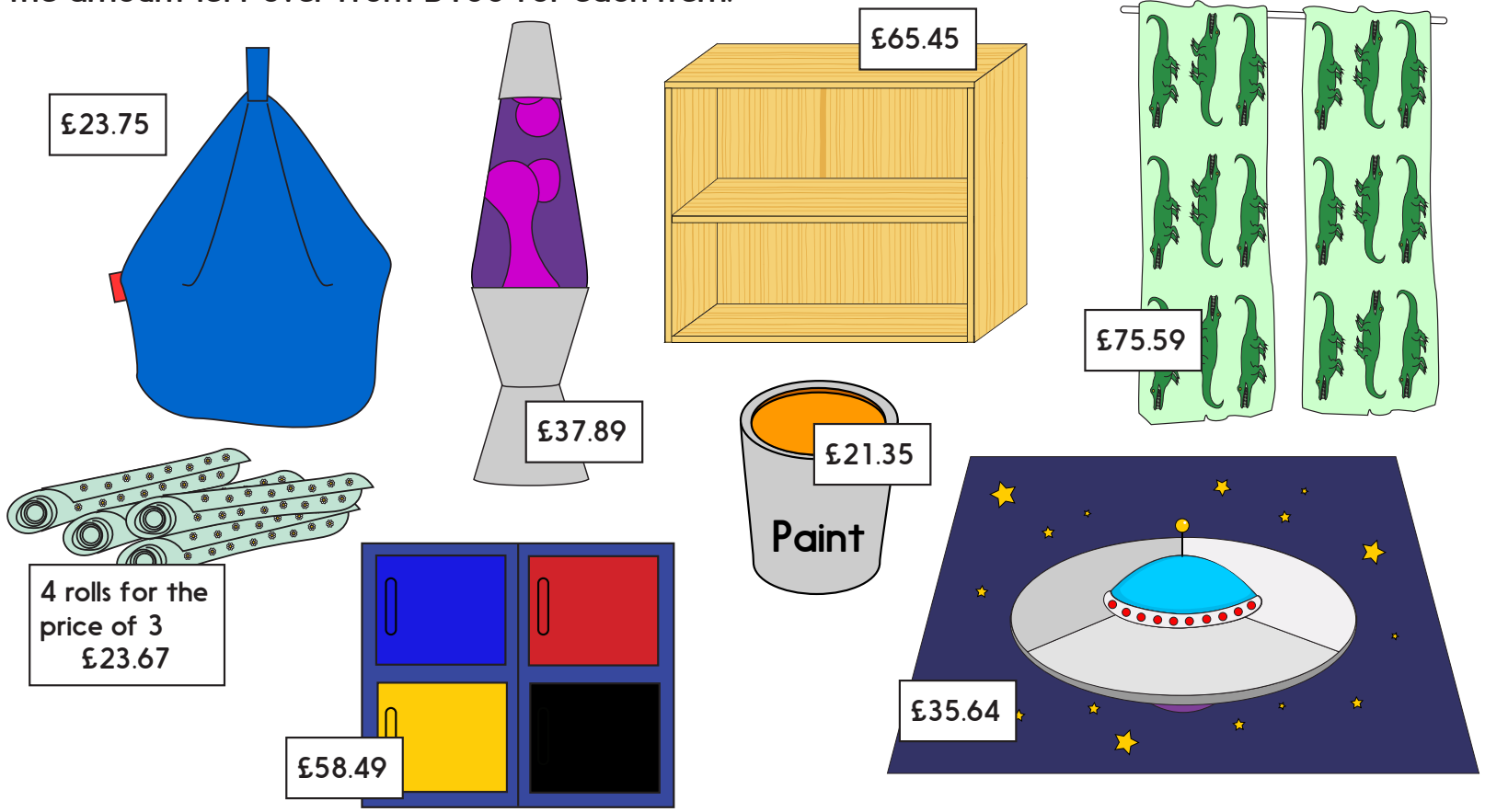

Find the amount left over from £100 for each item.

Choose two of your answers to check with addition.

Challenge

Choose two items with a total cost of less than £100. Work out how much would be left over from £100.

© Hamilton Trust