Name: _____ Date: _____

Science Assessment Year 2: Everyday Materials

/40 total marks

1. **Join** the **material** to an **item** that can be made from the material and then to its **properties**.

metal	table	gets hot easily, easy to clean
fabric	t-shirt	transparent and waterproof
plastic	toy bricks	soft and stretchy
wood	window	hard and strong
glass	pan	strong, can be chopped into different shapes

/10

2. Which material would be suitable for a towel?

_____

List two properties to explain why you have chosen this material.

1. _____
2. _____

/3

3. Tick **three** materials that would be **most suitable** for making a **spoon**.

wood plastic glass fabric metal rubber

/3

Total for this page

visit twinkl.com

4. Sort these objects into natural and humanly-constructed. Draw lines from the objects to the words natural and humanly-constructed.

natural

humanly-constructed

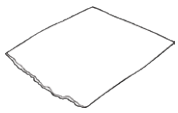
paper

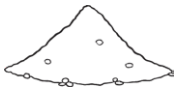
sand

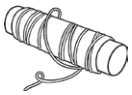
cotton

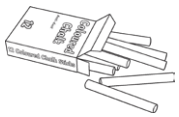
chalk

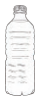
plastic bottle

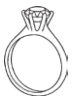
metal ring

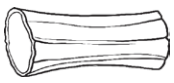
log

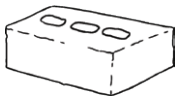
brick

/8

5. Sort these objects into the correct bins by drawing a line.

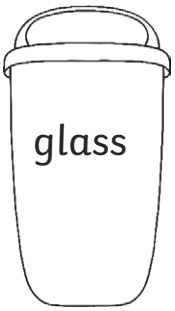
glass

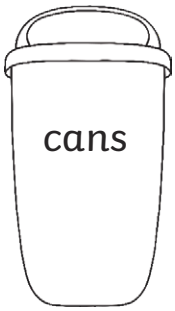
cans

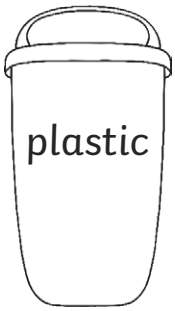
plastic

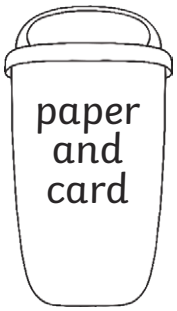
paper and card

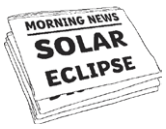

newspaper

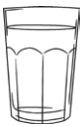
glass

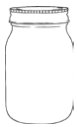
jam jar

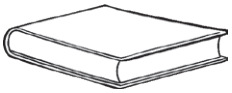
book

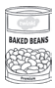

tin of baked beans

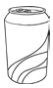
can of fizzy drink

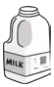

milk bottle

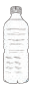
plastic bottle

/8

Total for this page

visit twinkl.com

6. Tick **three** materials that would be **most suitable** for making a drinking bottle?

plastic glass paper wood metal fabric

/3

7.

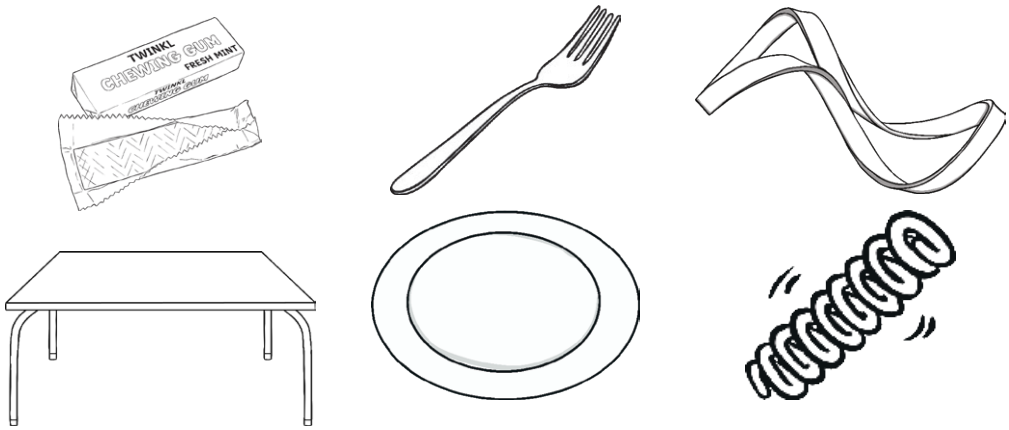

Circle the **three** items that can be **stretched**:

/3

8.

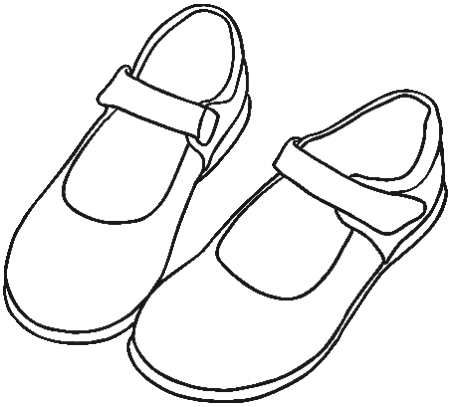

These shoes are made out of leather.

Give two reasons why leather is a good material for making shoes:

1. _____

2. _____

/2

Total for this page

visit twinkl.com