Leaf Classification Resource

Stage One

Are leaves simple or compound?

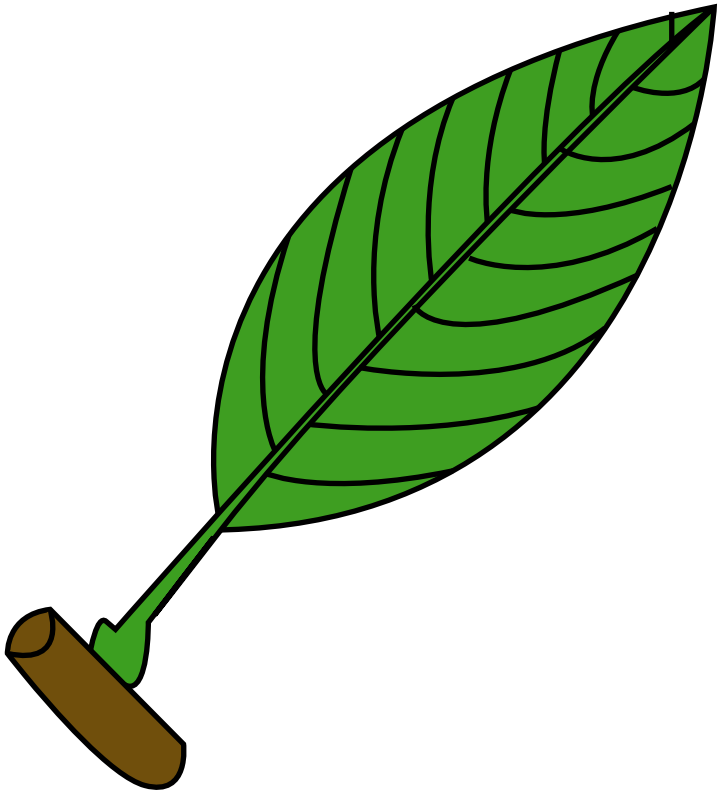

Simple Leaf

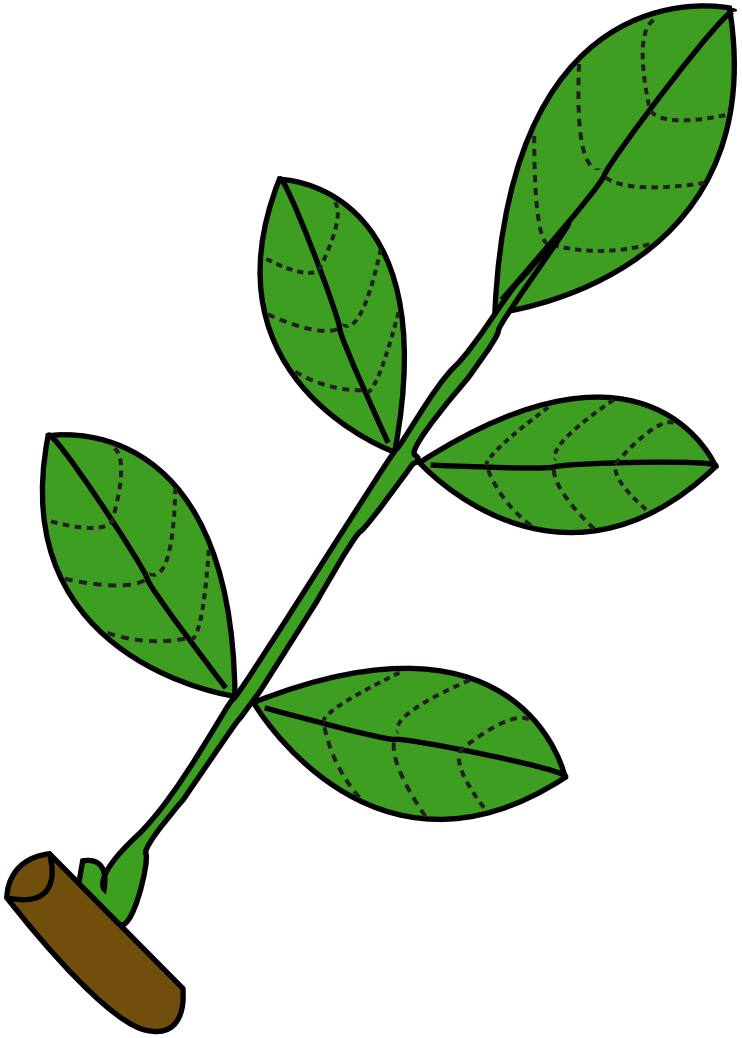

Compound Leaf

Leaf Classification Resource

Stage Two

If the leaves are simple, are they linear? or roundish? or lobed? or needle-like? or spiny?

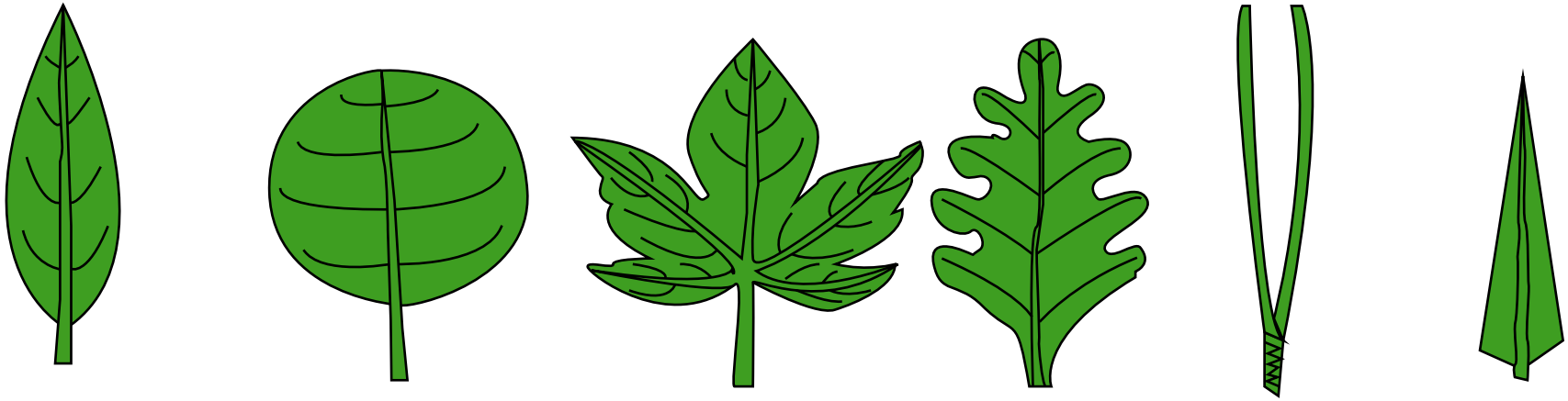

Or, if the leaves are compound, are they trifoliate? or pinnate? or palmate?

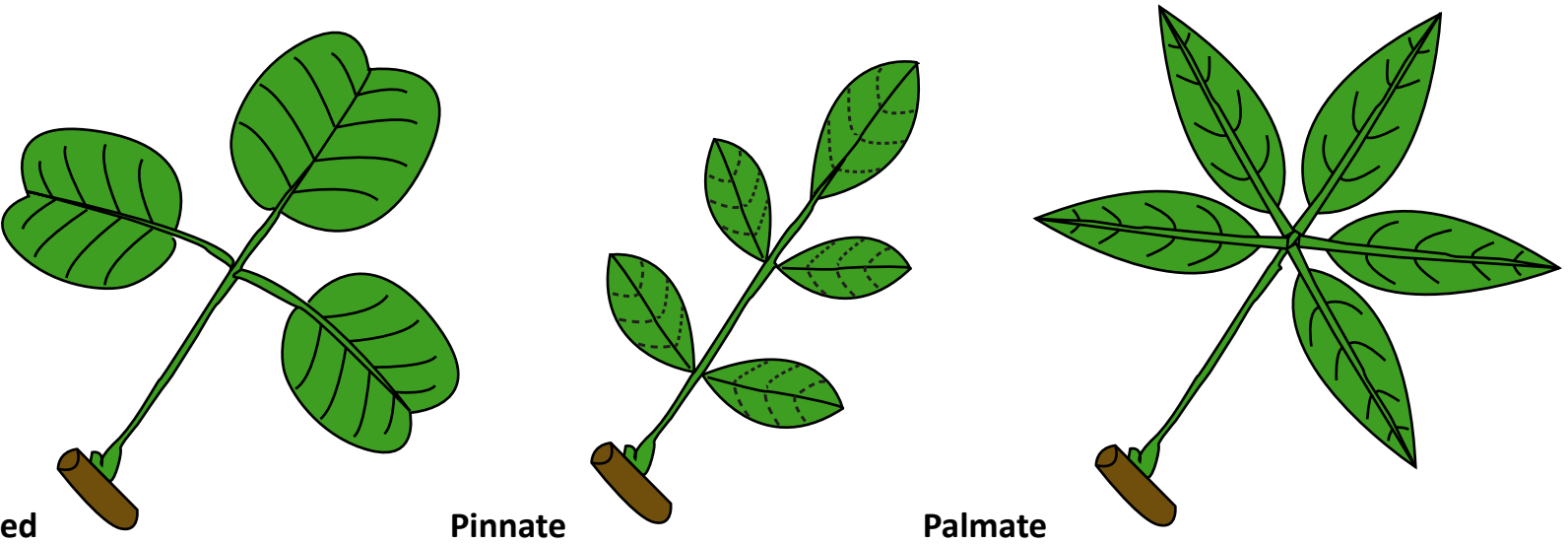

Stage Two

How are the leaves arranged on the stem? (Do not look at leaves at the tip of the twig, but lower down.)
Are they alternate or opposite? Simple or compound?

	ALTERNATE	OPPOSITE
SIMPLE	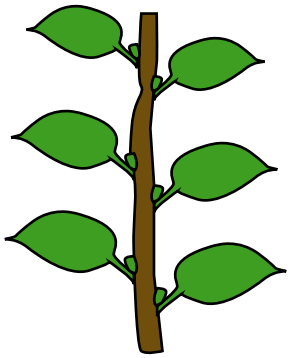	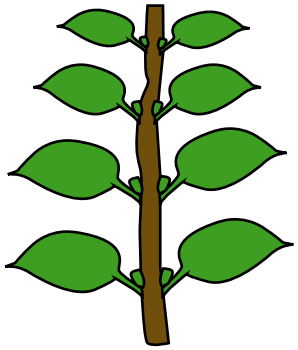
COMPOUND	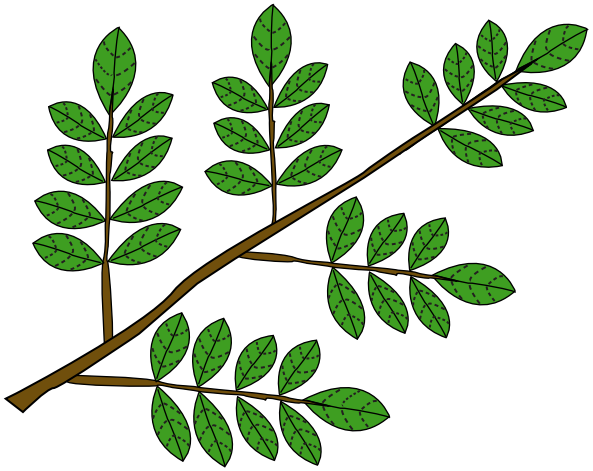	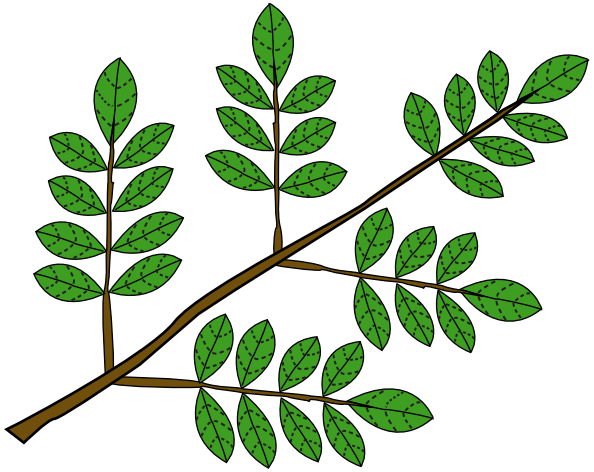