Hundredths

Sheet 2

Write as many equivalent fractions and decimals as you can to go with each 100 square.

$$0.2 = \frac{\square}{100} = \frac{1}{5}$$

1

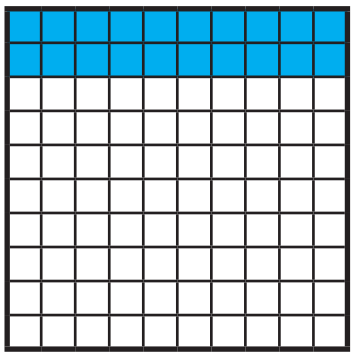

2

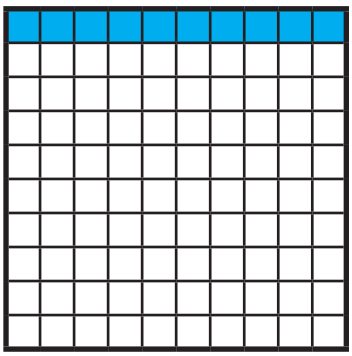

3

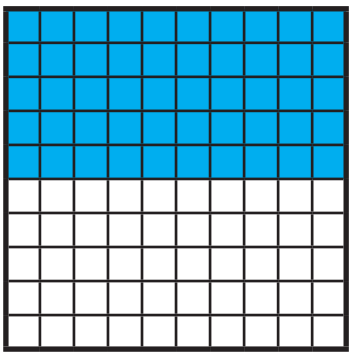

4

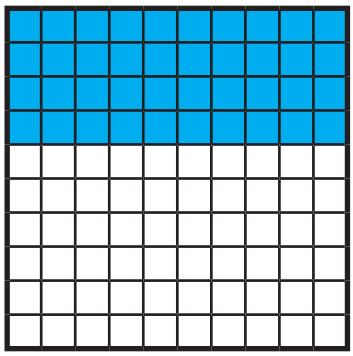

5

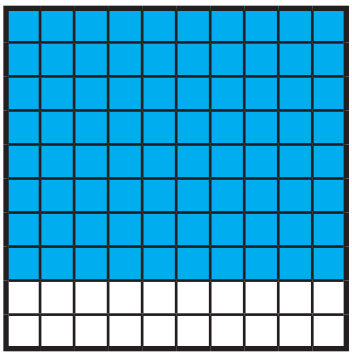

6

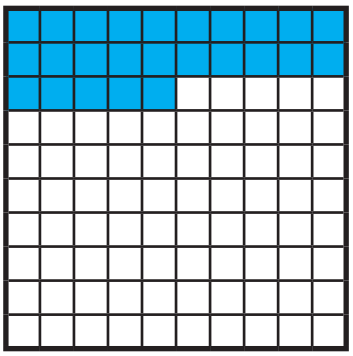

7

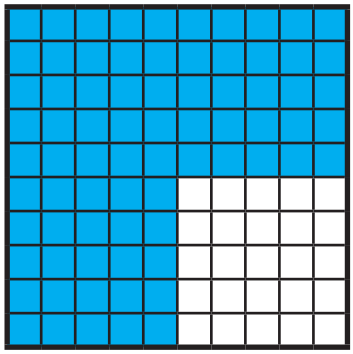

8

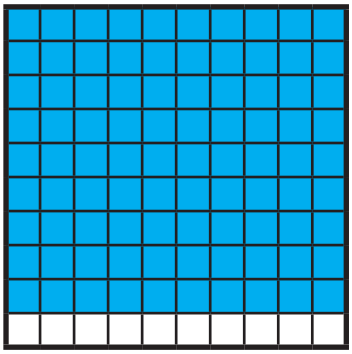

9

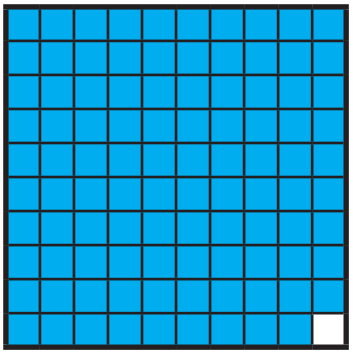

© Hamilton Trust