Estimation

Sheet 1

Estimate the number in each set. Count by ringing sets of 5 shapes.

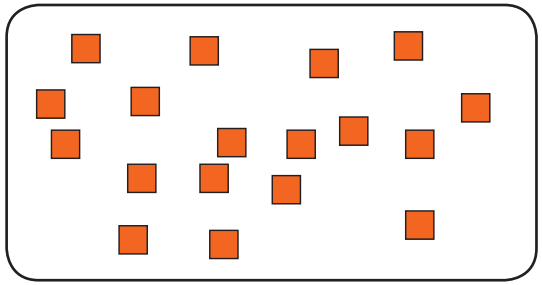

Estimate ☐ How many ☐

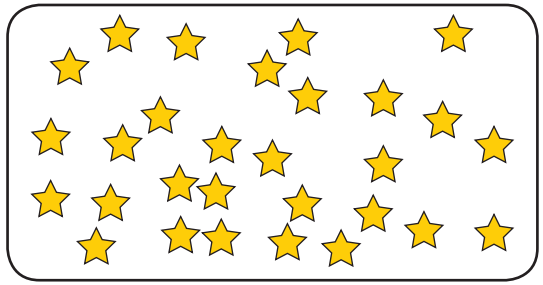

Estimate ☐ How many ☐

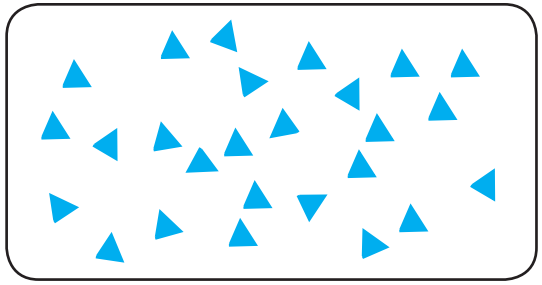

Estimate ☐ How many ☐

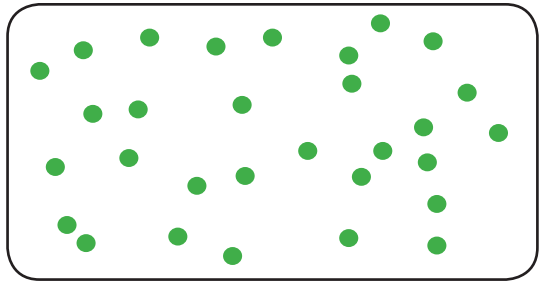

Estimate ☐ How many ☐

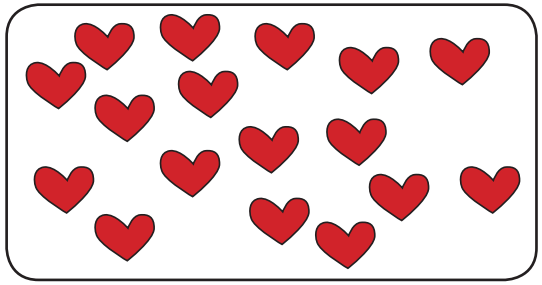

Estimate ☐ How many ☐

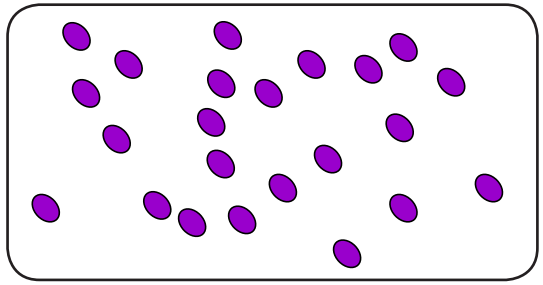

Estimate ☐ How many ☐

Challenge

Look around the classroom. Can you see a set of objects which contains between 30 and 50 things?

© Hamilton Trust