Splitting 10

Sheet 1

Colour each snake in two colours to match the additions.

1 + 9 = 10

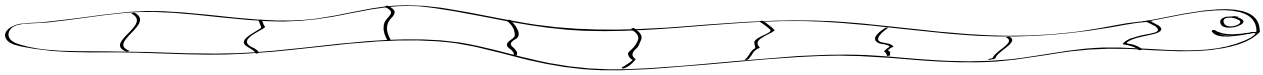

2 + 8 = 10

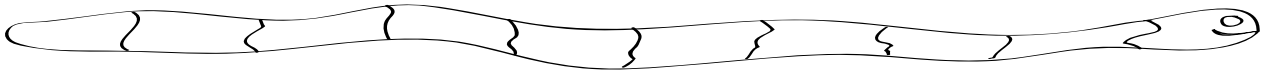

3 + 7 = 10

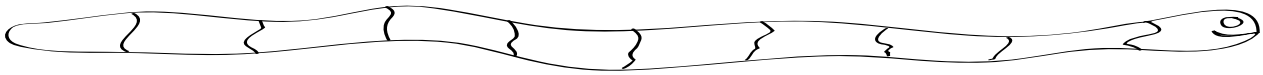

4 + 6 = 10

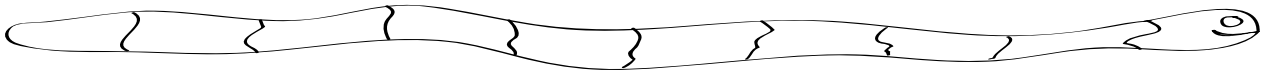

5 + 5 = 10

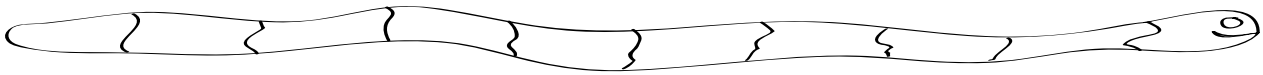

6 + 4 = 10

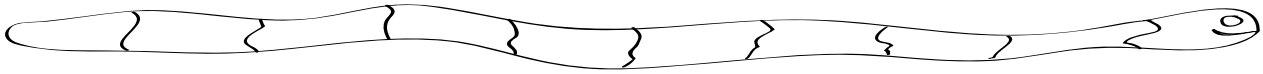

7 + 3 = 10

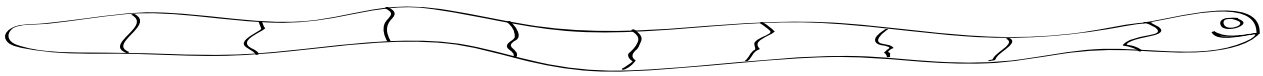

8 + 2 = 10

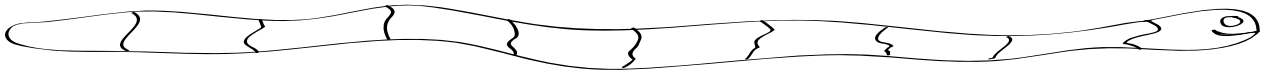

9 + 1 = 10

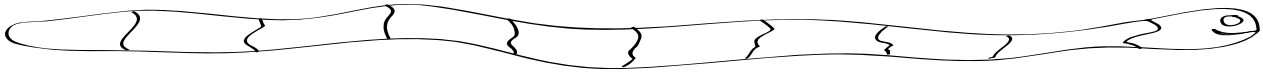

© Hamilton Trust

Number bonds to 10

Sheet 2

Fill in the missing numbers to complete the number sentences.

1. 8 + ☐ = 10
2. 4 + ☐ = 10
3. 3 + ☐ = 10
4. 9 + ☐ = 10
5. 10 + ☐ = 10
6. 2 + ☐ = 10
7. 1 + ☐ = 10
8. 7 + ☐ = 10
9. 5 + ☐ = 10
10. 6 + ☐ = 10

Challenge

Can you write all the similar number bonds pairs together, e.g.
0 + 10 = 10 and 10 + 0 = 10

How can you be sure you have found them all?

© Hamilton Trust